Ai Tong School
Formative Assessment 2015
Term 1 Topical Review (2)
Addition and Subtraction within 1000/Word Problems

Name: _____ Date : _____

Class : 2 _____

Section A

Add or subtract the following carefully.

1.

$$\begin{array}{r} 195 \\ -\ 23 \\ \hline \\ \hline \end{array}$$

2.

$$\begin{array}{r} 806 \\ +\ 52 \\ \hline \\ \hline \end{array}$$

3.

$$\begin{array}{r} 67 \\ +\ 35 \\ \hline \end{array}$$

4.

$$\begin{array}{r} 965 \\ -\ 28 \\ \hline \\ \hline \end{array}$$

5.

$$\begin{array}{r} 138 \\ -\ 84 \\ \hline \\ \hline \end{array}$$

6.

$$\begin{array}{r} 256 \\ +\ 92 \\ \hline \\ \hline \end{array}$$

7. Find the sum of 564 and 239.

Ans: ☐

8. 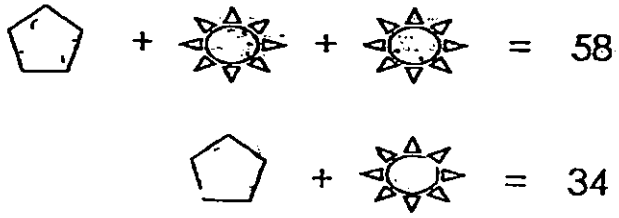

What is the value of 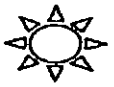 ?

Ans: ☐

9. The sum of two numbers is 589. If the smaller number is 145, find the bigger number.

Ans: ☐

10.

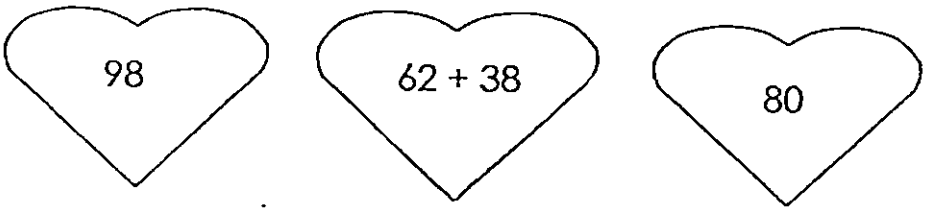

<u>Circle</u> the heart with the **greatest** value.

11.

$$\begin{array}{r} 574 \\ -\ 23\square \\ \hline 336 \\ \hline \end{array}$$

What is the missing number in the $\square$?

Ans: $\square$

12. Find the values of A and B.

$$\boxed{A} \xrightarrow{+80} \boxed{B} \xrightarrow{+140} \boxed{500}$$

A: $\square$

B : $\square$

13. 293 = $\square$ - 348

14. Subtract 319 from 800.

Ans: $\square$

Section B

15.

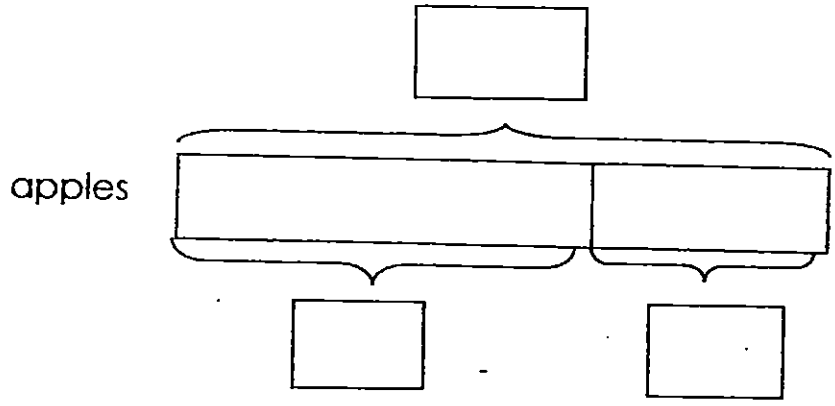

Complete the model below by filling in the boxes with the **correct numbers** and **a question mark [?]**.

Sandra bought 420 apples.
She used some of the apples to bake some pies.
After that, she had 157 apples left. How many apples were used to bake the pies?

16.

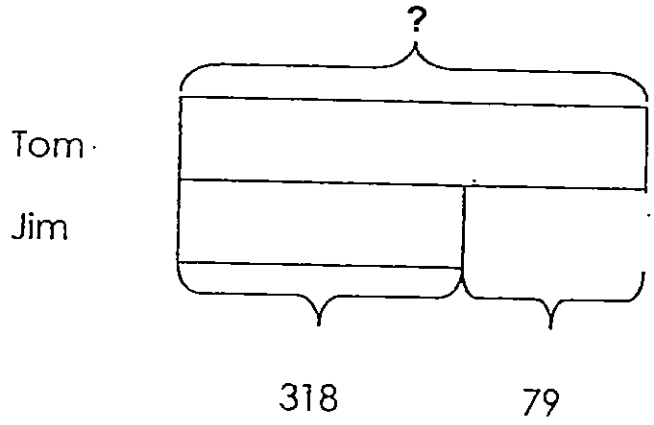

Study the model. Fill in the blanks below.

Jim has _____ marbles.

Tom has _____ more marbles than Jim.

Tom has _____ marbles.

17.

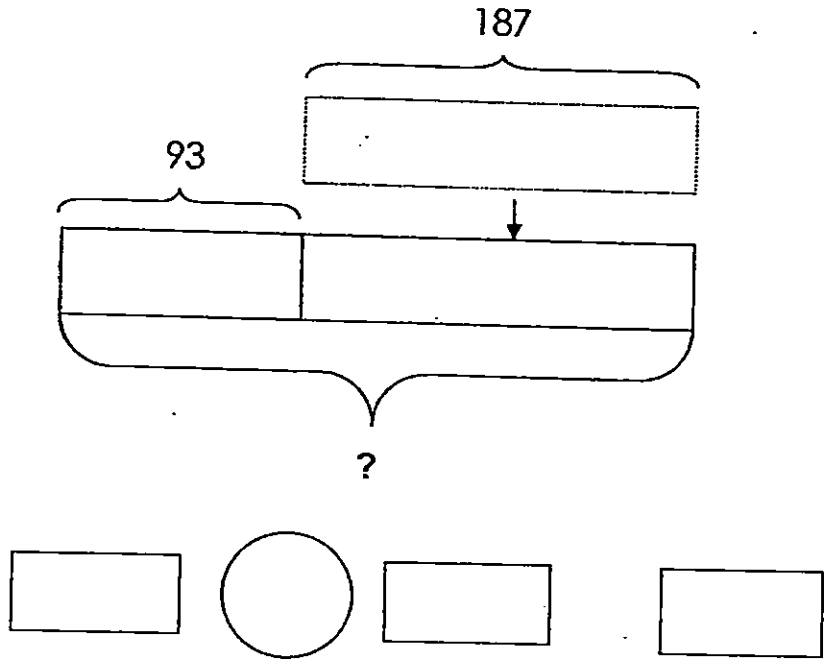

93 boys were seated at the stadium.
187 girls joined them at the stadium.
How many children were there at the stadium?

There were _____ children at the stadium.

18.

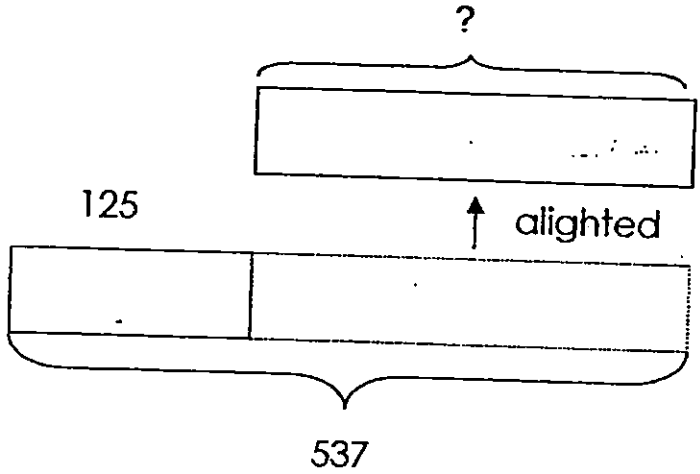

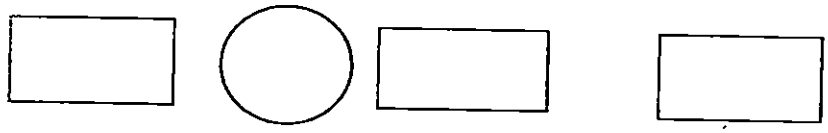

There were 537 passengers on a plane.
Some of them alighted at the airport.
125 passengers were left on the plane.
How many passengers alighted at the airport?

_____ passengers alighted at the airport.

19.

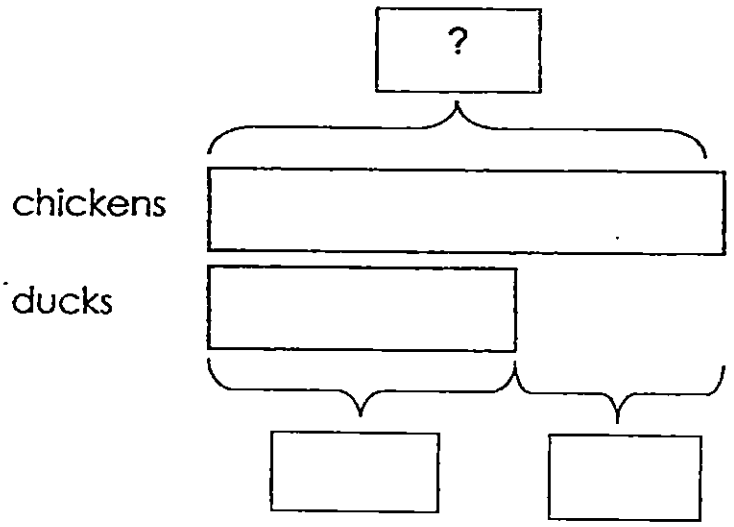

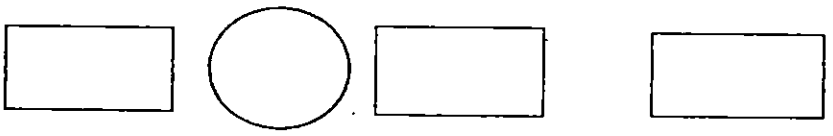

Complete the model below by filling in the boxes.
Show your working carefully.

Farmer Lee had 159 more chickens than ducks on the farm.
If he had 367 ducks on the farm,
how many chickens did Farmer Lee have?

Farmer Lee had _____ chickens on the farm.

20.

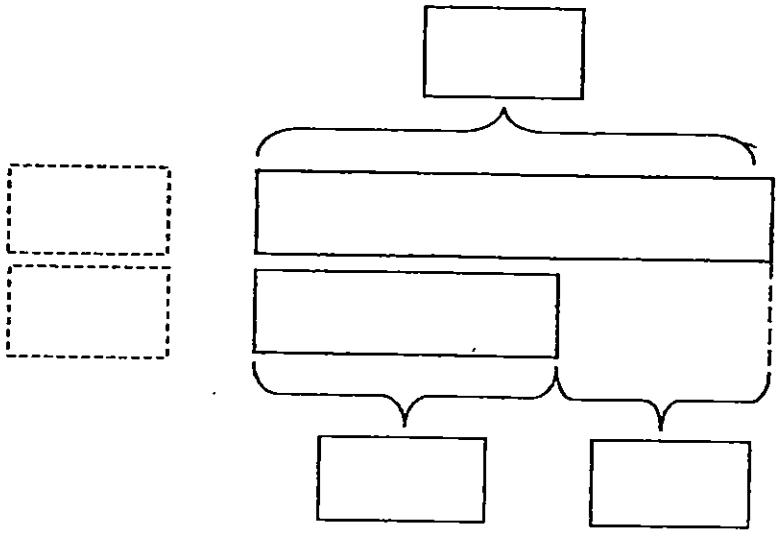

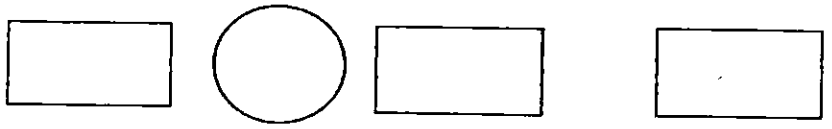

Alice read 416 pages of a book on Monday. She read 127 more pages than John.

How many pages of the book did John read?

John read _____ pages of the book.

Check your work carefully ☺

Primary School Test Paper Singapore
Save Your Money, Save Your Time, No More Worries
Powered by www.testpaper.biz

EXAM PAPER 2015
LEVEL : PRIMARY 2
SCHOOL : AI TONG SCHOOL
SUBJECT : MATHEMATICS
TERM : TERM 1 TOPICAL REVIEW 2

Q1. 172 Q2. 858 Q3. 102 Q4. 937

Q5. 54 Q6. 348 Q7. 803 Q8. 24

Q9. 444 Q10. 62+38

Q11. 8 Q12. A: 280, B: 360

Q13. 641 Q14. 481

Q15. **SEE PICTURE**

Q16. Jim has 318 marbles.
Tom has 79 more marbles than Jim.
Tom has 397 marbles.

Q17. 93+187=280
There were 280 children at the stadium.

Q18. 537-125=412
412 passengers alighted at the airport.

Q19. **SEE PICTURE**

Q20.

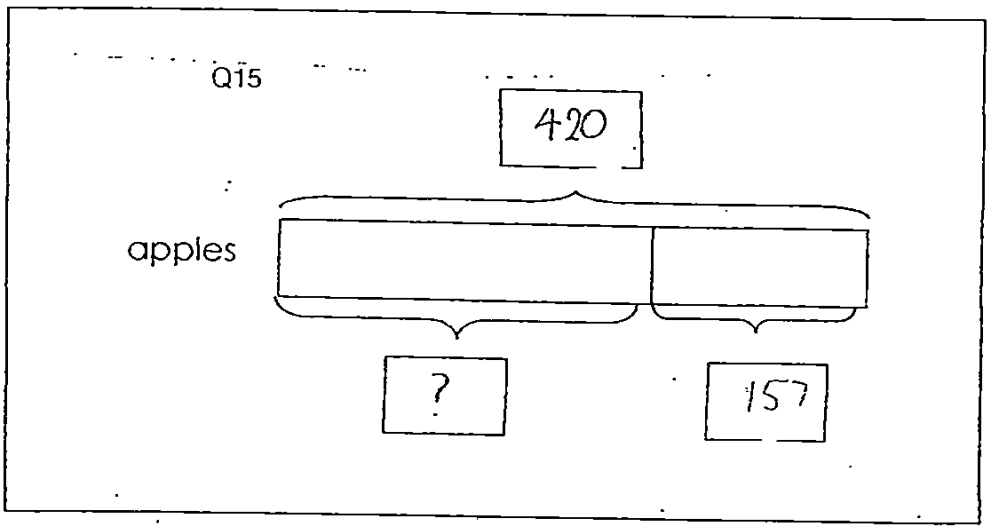

SEE PICTURE

Get PSJ Private Tutor to Guide you through Exams Now!
Contact www.privatetutor.com.sg

19.

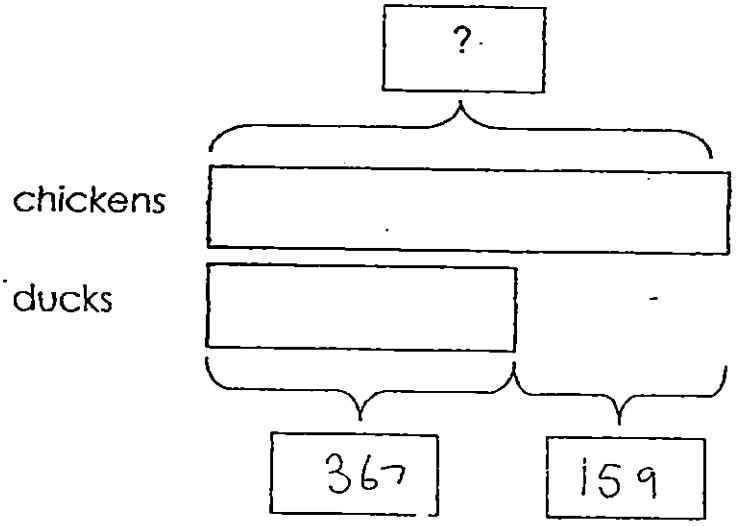

Complete the model below by filling in the boxes.
Show your working carefully.

Farmer Lee had 159 more chickens than ducks on the farm.
If he had 367 ducks on the farm,
how many chickens did Farmer Lee have?

367 + 159 = 526

Farmer Lee had 526 chickens on the farm.

20.

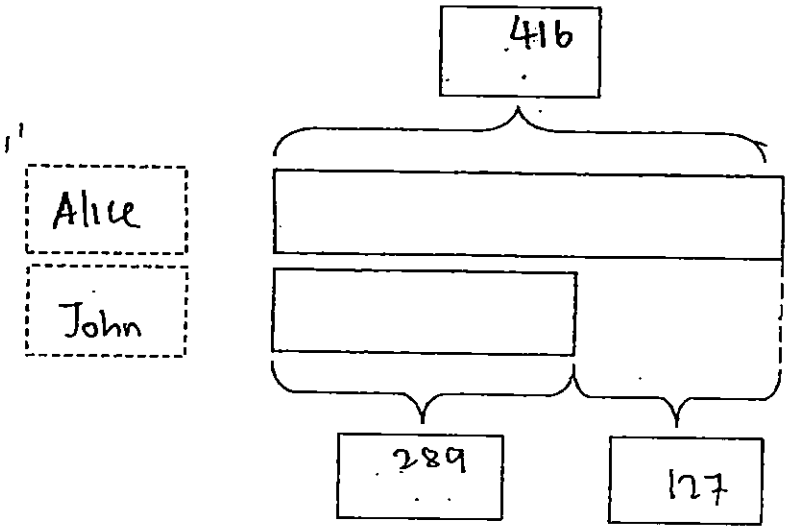

Alice read 416 pages of a book on Monday.
She read 127 more pages than John.

How many pages of the book did John read?

416 − 127 = 289

John read 289 pages of the book.

Check your work carefully. ☺