Rosyth School
Topical Test for 2015
SCIENCE
Primary 3

Name: _____ Total Marks: ___ / 30

Class: Pr 3 _____ Register No. _____ Duration: 50min

Date: 2 March 2015 Parent's Signature: _____

Instructions to Pupils:
1. Do not open the booklet until you are told to do so.
2. Follow all instructions carefully.
3. This paper consists of 2 sections, Part I and Part II.
4. For questions 1 to 7, write the correct answer in the brackets provided.
5. For questions 8 to 12, give your answers in the spaces provided in Part II.

	Maximum	Marks Obtained
Part I	**14 marks**	
Part II	**16 marks**	
Total	**30 marks**	

* This booklet consists of 10 pages. (pg. 1 to 10)

Part I (14 marks)

For each question from 1 to 7, four options are given. One of them is the correct answer. Make your choice (1, 2, 3 or 4). Write the correct answer in the bracket provided.

1. Study the classification table below.

Things	
Non-living things	Living things
ice	tree
fan	bird
chair	cloud
newspaper	snake

Which one of the things above has been classified wrongly?

(1) ice (2) fan
(3) tree (4) cloud

( )

2.

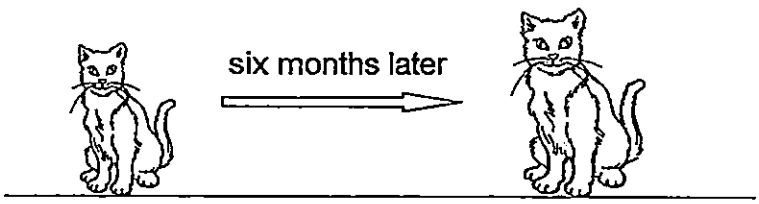

Which characteristic of living things does the picture below show?

(1) Living things can grow.
(2) Living things can reproduce.
(3) Living things can move from one place to another.
(4) Living things can respond to changes around them.

( )

3. Mrs Lee was cooking in the kitchen when she realised that her baby was crying in the room. Which one of the sense organs did she use?

(1) Ears (2) Nose
(3) Skin (4) Tongue

( )

4.

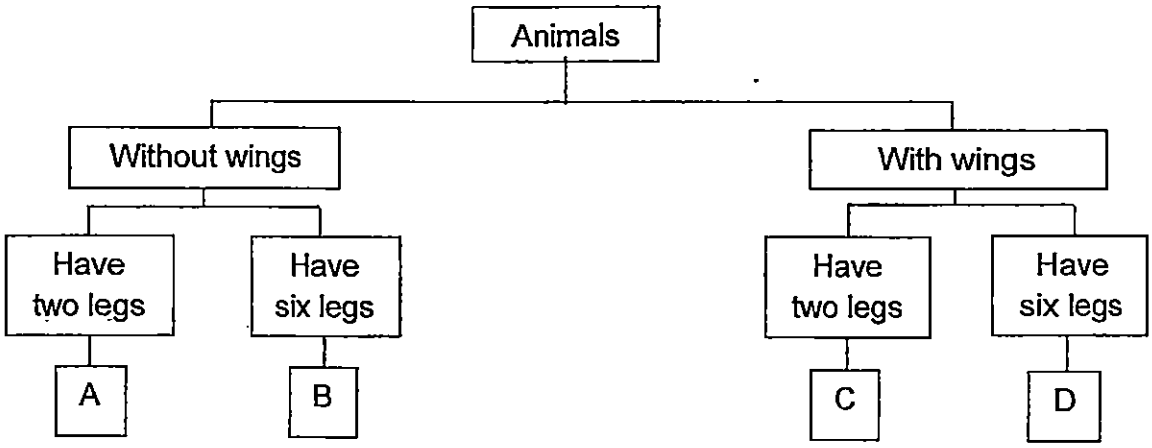

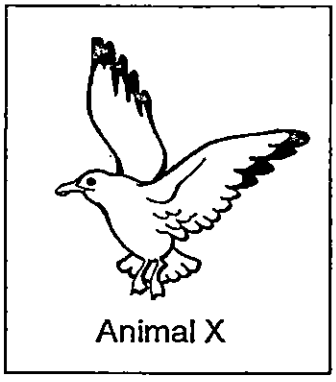

Study the classification diagram below.

Which group in the classification diagram above does Animal X belong to?

(1) A (2) B
(3) C (4) D

( )

5. Study the table below carefully. A tick (✓) shows that the animal has the characteristic.

Animals	Has two legs	Has wings	Has hair as outer covering	Adult lives both on land and in water
X		✓		
Y			✓	
Z				✓

Three students made a statement on each of the animal in the classification diagram above. Which of the following statement(s) is/are correct?

Alice : Animal X must be a bird as it has wings.
Betty : Animal Y is a mammal as it has hair as its outer covering.
Charlie : Animal Z is an amphibian as it lives on land and in water at adult stage.

1) Betty only
2) Charlie only
3) Alice and Betty
4) Betty and Charlie

( )

6.

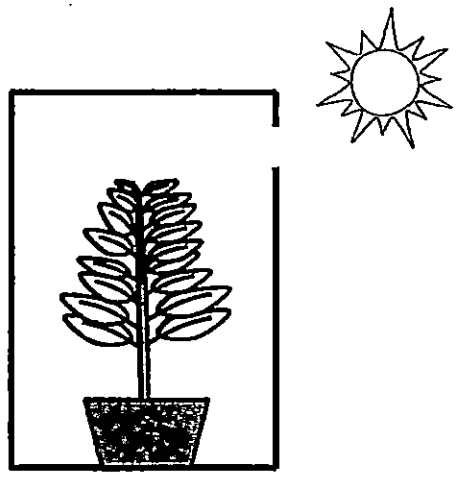

A plant was put into a wooden box as shown in the diagram below. It was given enough water daily.

Which of the following diagram best shows how the plant would look like a few days later?

(1)

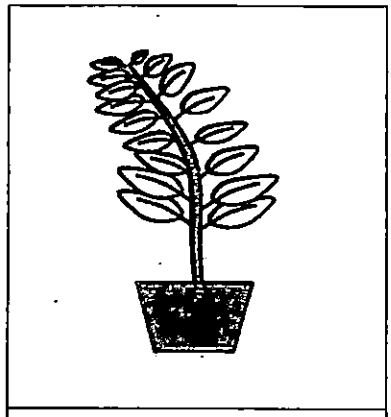

(2)

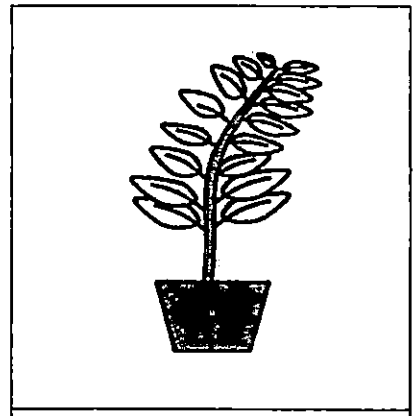

(3)

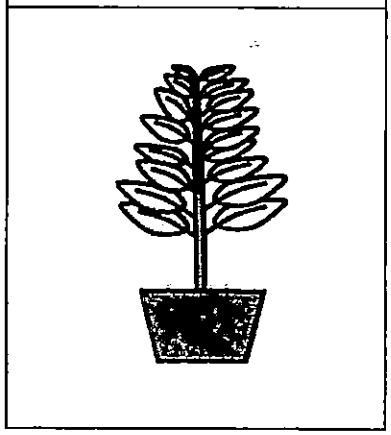

(4)

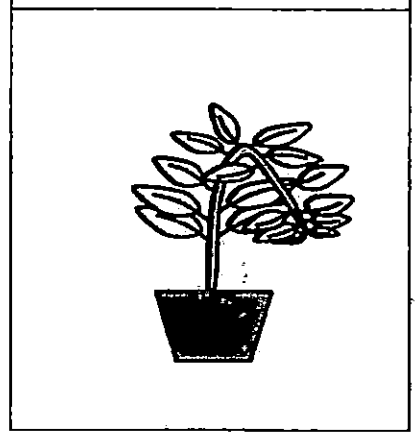

( )

7.

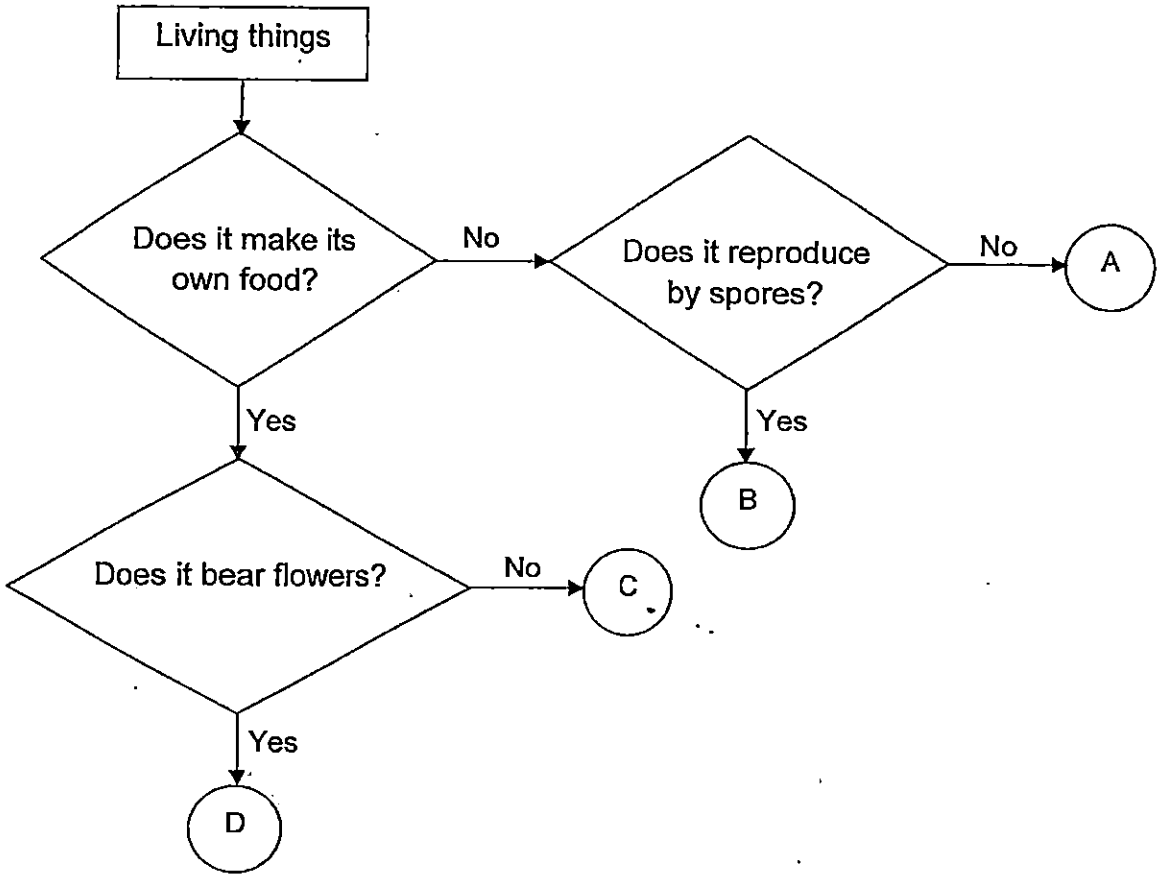

Study the flowchart below carefully.

Jim saw a pot of plant when he visited the Science garden. He turned the underside of the leaves and found neatly arranged spore bags.
Based on Jim's observation, in which group can the plant be placed?

(1) A
(2) B
(3) C
(4) D

( )

End of Part I

Part II (16 marks)

For questions 8 to 12, write your answers in the blanks provided.

8.

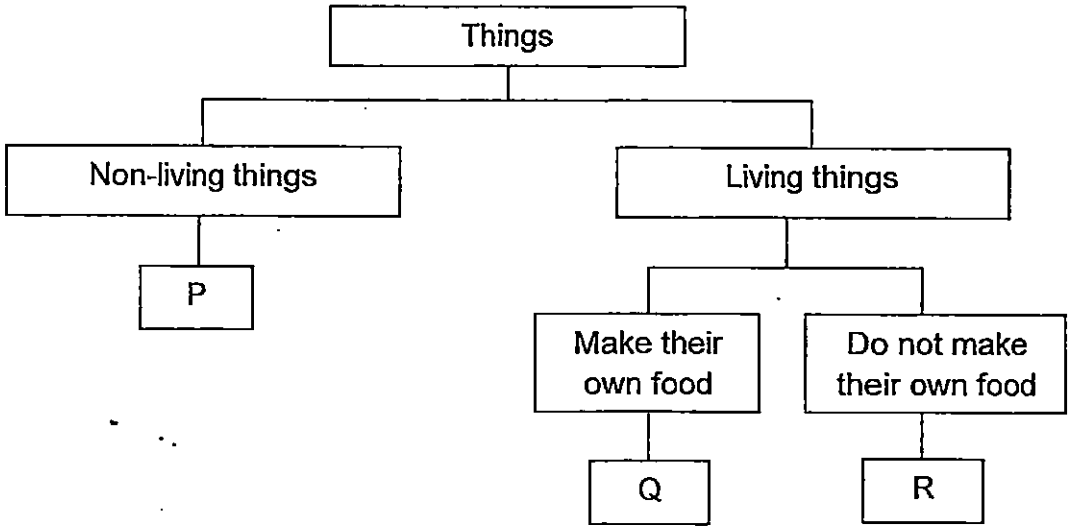

Study the classification diagram below.

(a) Based on the classification diagram above, state the difference between Q and R. (1m)

_____

_____

(b) Based on the classification diagram above, write the letter (P, Q or R) that best represents the following things in the given boxes below. (1m)

(i) Table : [ ]

(ii) Mushroom : [ ]

9. Jane has a toy car and a puppy.

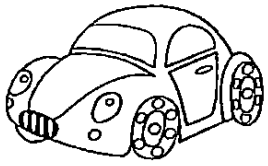

toy car

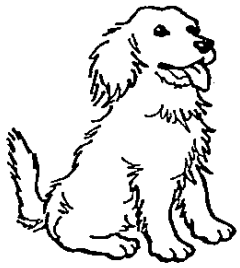

puppy

(a) Complete the table below by writing ' toy car '.and 'puppy' in the correct boxes. (1m)

Things	Can it move?	Can it grow?	Does it respond to changes?
(i)_____	Yes	Yes	Yes
(ii)_____	Yes	No	No

(b) Jane said that the toy car is a living thing as it can move. Do you agree with Jane? Support your answer with two reasons. (2m)

_____

_____

10.

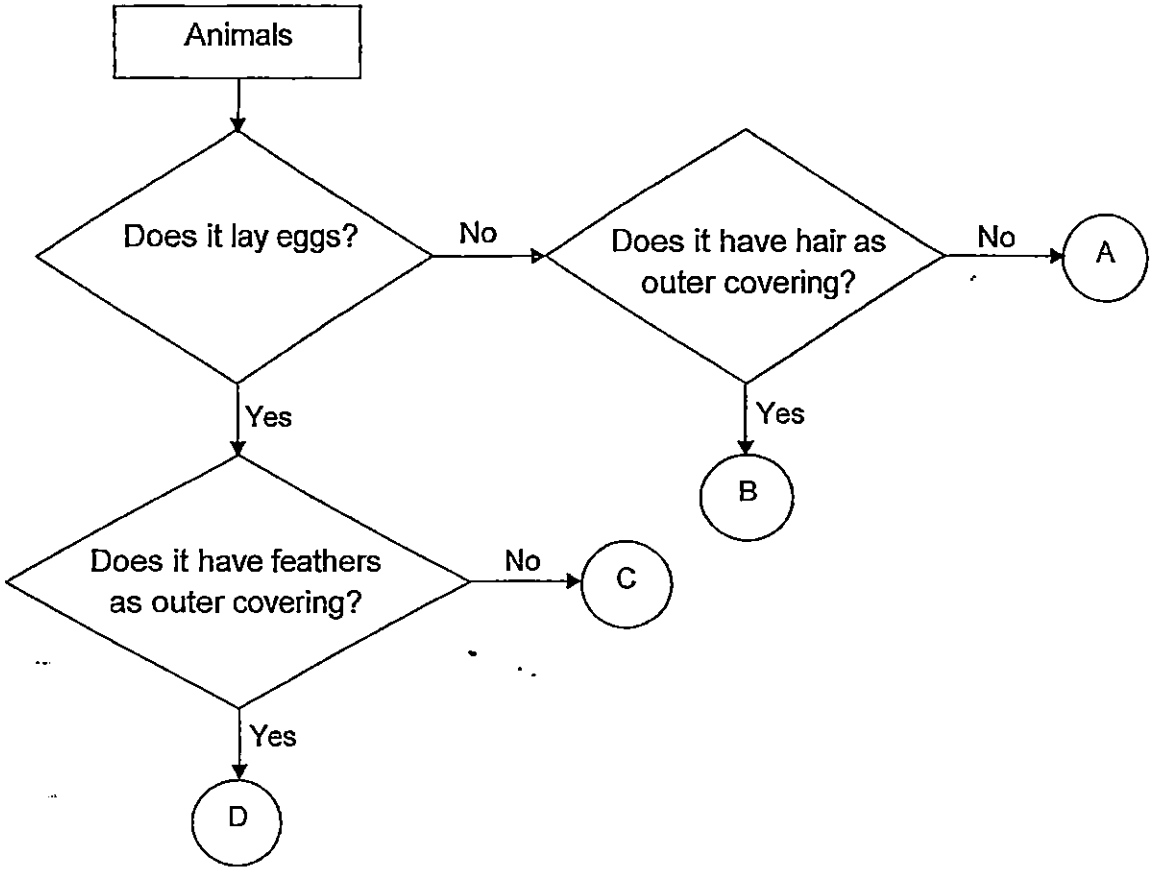

Study the flowchart below carefully.

(a) From the flowchart, state the similarity between Animal A and Animal B. (1m)

_____

_____

(b) From the flowchart, state the difference between Animal C and Animal D. (1m)

_____

_____

(c) Ali said that Animal D can be a chicken. Do you agree with him? Support your answer with a reason. (1m)

_____

_____

11.

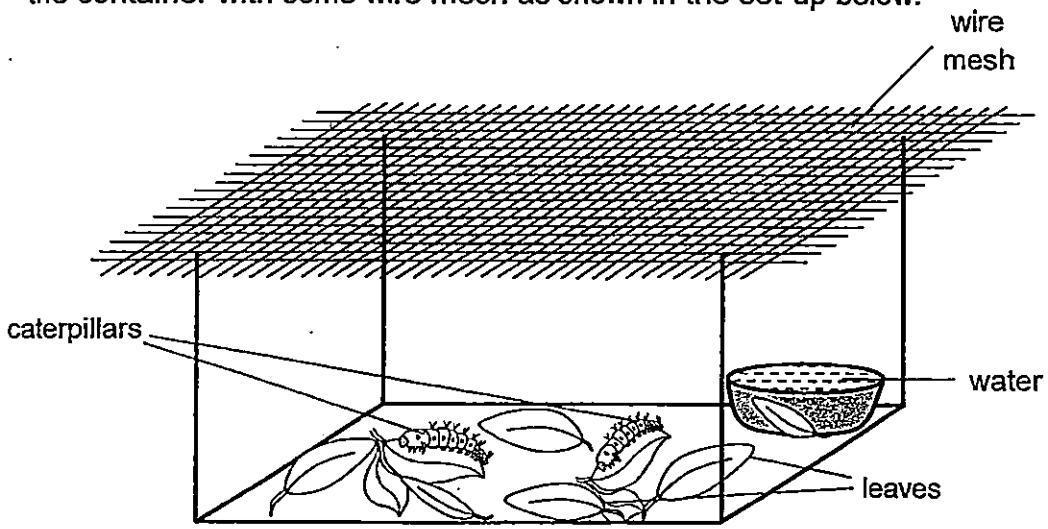

Tom put two caterpillars in a container with some water and leaves. He covered the container with some wire mesh as shown in the set-up below.

(a) What would most likely happen to the number of leaves in the container after a few days? (1m)

_____

_____

(b) Based on the above set-up, state the needs of living things. (1m)

_____

_____

(c) Give a reason why Tom used the wire mesh to cover the container instead of a container lid. (1m)

_____

_____

(d) Tom noticed that the caterpillars were on the wire mesh an hour later. State the characteristic of living things that is observed. (1m)

_____

_____

12. Study the classification table below.

Living Things	
Group A	Group B
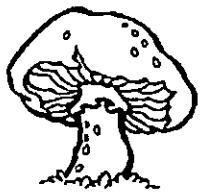 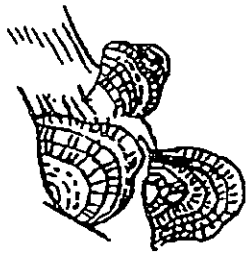	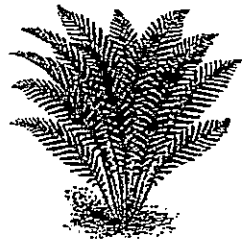 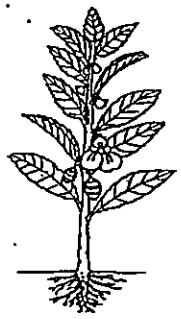

(a) Which group of living things do Group A and B belong to? (2m)

Group A : _____

Group B : _____

(b) Group A does not need sunlight but Group B needs sunlight to survive. Explain why. (2m)

_____

_____

_____

End Of Paper

Primary School Test Paper Singapore
Save Your Money, Save Your Time, No More Worries
Powered by www.testpaper.biz

EXAM PAPER 2015
LEVEL : PRIMARY 3
SCHOOL : ROSYTH SCHOOL
SUBJECT : SCIENCE
TERM : CA1

Q 1	Q 2	Q 3	Q 4	Q 5	Q 6	Q 7
4	**1**	**1**	**3**	**4**	**2**	**3**

Q8a. R cannot make its own food but Q can .

Q8b. (i0 Table : P Q8b (ii) R

Q9a. (i) puppy Q9a (ii) toy car

Q9b. No, the toy car cannot grow and respond to changes , living things can grow and respond to changes.

Q10a. Both of them do not lay eggs.

Q10b. Animal C does not have feathers but animal D has feathers.

Q10c. Animal D, because chickens have feathers and lay eggs and animal D dos has both.

Q11a. There will be lesser leaves because the caterpillars will eat the leaves.

Q11b. Living things need air, food and water.

Q11c. Tom used wire mesh because it lets in air for the caterpillar to breathe but a container lid does not.

Q11d. Living things move by themselves.

Q12a. Fungi / Plants

Q12b. Group A (Fungi) feeds on the rotting food / trees food and does not need sunlight to survive while Group B (plants) need sunlight to make food to survive.

Get PSJ Private Tutor to Guide you through Exams Now!
Contact www.privatetutor.com.sg