Rosyth School
First Semestral Assessment 2015
Primary 5 Mathematics

Name: _____ Register No. _____

Class: Pr 5 - _____

Date: 12th May 2015 Parent's Signature: _____

Total Time for Booklets A and B : 50 minutes

PAPER 1
(Booklet A)

Instructions to Pupils:

1. Do not open this booklet until you are told to do so.
2. Follow all instructions carefully.
3. Shade your answers in the Optical Answer Sheet (OAS) provided.
4. You are **not** allowed to use a calculator.
5. Answer all questions.

Section	Maximum Mark	Marks Obtained
Paper 1 (Booklet A)	20	

* This booklet consists of 7 pages (including this cover page)

Questions **1** to **10** carry 1 mark each. Questions **11** to **15** carry 2 marks each. For **each question, four options are given. One of them is the correct answer. Make** your choice (1, 2, 3 or 4). Shade the oval (1, 2, 3 or 4) on the Optical Answer Sheet.

(20 marks)

---

1. Which of the following numbers is two million and fourteen thousand, five hundred and six?

   (1) 2 014 056
   (2) 2 014 506
   (3) 2 140 056
   (4) 2 140 506

2. Which of the following numbers are common factors of 12 and 18?

   1) 3 and 6
   2) 3 and 8
   3) 4 and 6
   4) 4 and 8

3. The amount Mr Koh paid for his apartment was $960 000 when rounded off to the nearest ten thousand. Which of the following could be the actual cost of the apartment?

   (1) $950 999
   (2) $954 999
   (3) $964 499
   (4) $965 499

4. **700 000 + [ ] + 5000 + 400 30 + 2 = 765 432**

   What is the missing number in the box?

   (1) 60
   (2) 600
   (3) 6 000
   (4) 60 000

5. There were 50 children and 300 adults during a farm visit. What fraction of the visitors were children?

(1) $\frac{1}{7}$

(2) $\frac{1}{6}$

(3) $\frac{1}{5}$

(4) $\frac{6}{7}$

6. Which of the following has the same value as $\frac{15}{500}$?

(1) 0.015
(2) 0.150
(3) 0.030
(4) 0.300

7. Which of the following is greater than $\frac{5}{8}$?

1) $\frac{1}{2}$

2) $\frac{2}{3}$

3) $\frac{4}{7}$

4) $\frac{5}{9}$

(Go on to the next page)

8.

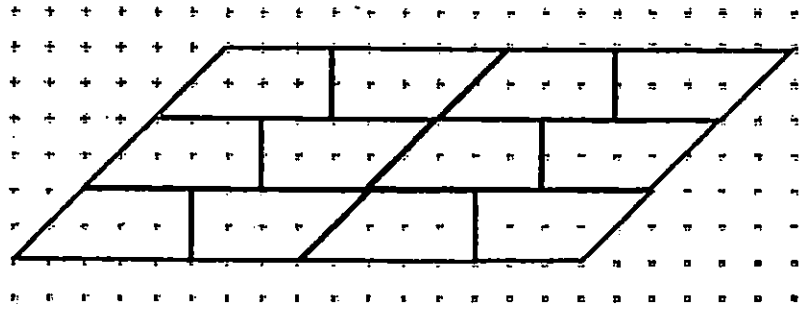

Which of the following shapes will form the tessellation shown below?

(1) 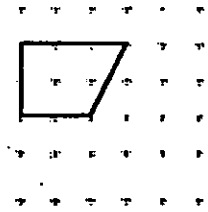

(2) 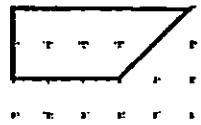

(3) 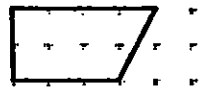

(4) 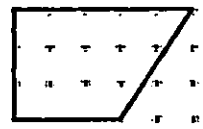

(Go on to the next page)

9.

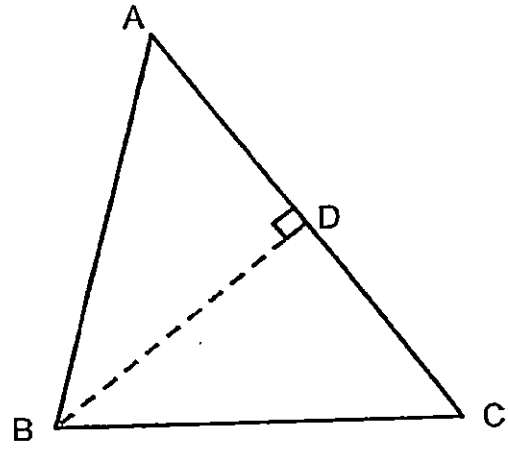

The figure below shows a triangle ABC. Which of the following lines is the height of this triangle?

(1) AB
(2) BC
(3) AC
(4) BD

10. The table below shows the number of cars a mechanic repaired in the morning and afternoon last week.
On how many days was the mechanic able to repair at least 3 cars?

Day	Number of Cars Repaired	
	Morning	Afternoon
Monday	2	1
Tuesday	3	2
Wednesday	1	1
Thursday	0	3
Friday	3	1
Saturday	3	0

(1) 5
(2) 2
(3) 3
(4) 4

11.

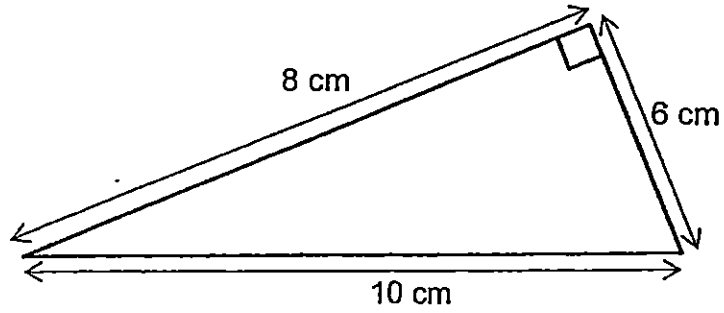

Find the area of the triangle below. The figure is not drawn to scale.

(1) 24 cm^2
(2) 30 cm^2
(3) 40 cm^2
(4) 48 cm^2

12.

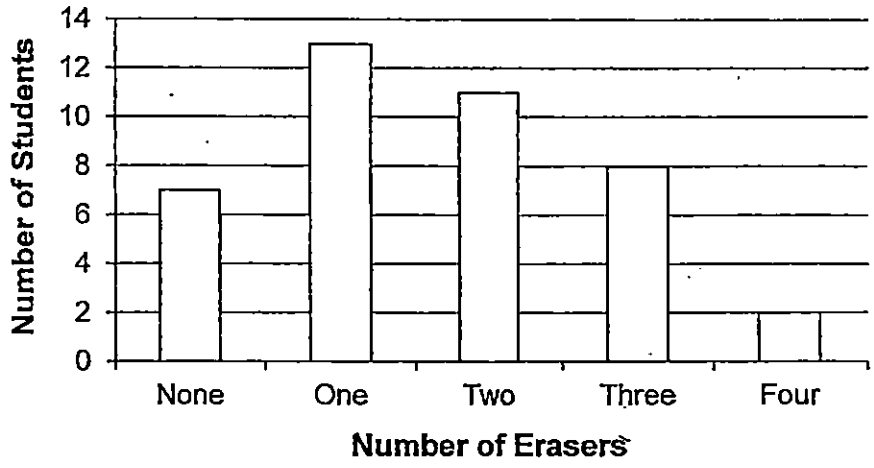

Mdm Aziza counted the number of erasers each student in her class has in their pencil cases. She recorded the information in a bar graph shown below. What is the total number of erasers the students have?

(1) 34
(2) 41
(3) 64
(4) 67

13.

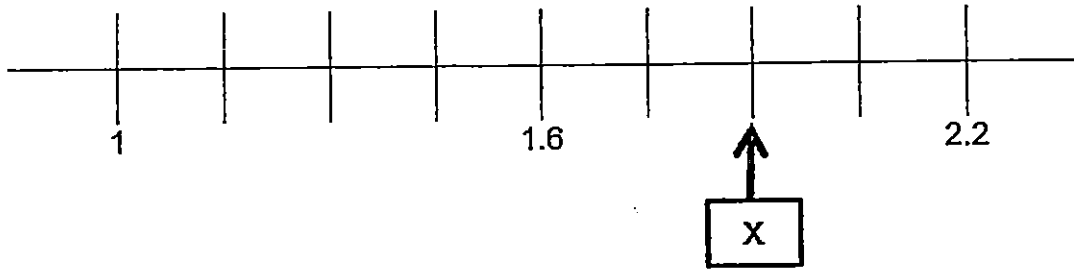

In the number line below, find the value of X.

(1) 1.62
(2) 1.80
(3) 1.90
(4) 2.00

14. Mei Ling bought a television and a computer.

The mass of the television was 12 kg.

$\frac{3}{5}$ of the computer weighs as much as $\frac{3}{4}$ of the television.

What was the mass of the computer?

(1) $7\frac{1}{5}$ kg

(2) 9 kg

(3) $9\frac{3}{5}$ kg

(4) 15 kg

15. There were as many boys as girls in a hall. $\frac{2}{3}$ of the boys and $\frac{1}{6}$ of the girls ~~left~~ went for recess. What fraction of the class went for recess?

(1) $\frac{1}{9}$

(2) $\frac{1}{3}$

(3) $\frac{5}{12}$

(4) $\frac{5}{6}$

Go on to Booklet B

Rosyth School
First Semestral Assessment 2015
Primary 5 Mathematics

Name: _____ Register No. _____

Class: Pr 5 -_____

Date: 12th May 2015 Parent's Signature: _____

Total Time for Booklets A and B : 50 minutes

PAPER 1
(Booklet B)

Instructions to Pupils:

1. Do not open this booklet until you are told to do so.
2. Follow all instructions carefully.
3. You are **not** allowed to use a calculator.
4. Answer all questions.

Section	Maximum Mark	Marks Obtained
Paper 1 (Booklet B)	20	

*** This booklet consists of 6 pages (including this cover page)**

Questions **16** to **25** carry 1 mark each. Write your answers in the spaces provided. For questions which require units, give your answers in the units stated.

(10 marks)

---

16. Fill in the blank with the correct number to complete the number pattern.

9 322, 9 302, _____ , 9 262, 9 242

Ans: _____

17. Find the sum of $\frac{3}{4}$ and $\frac{2}{9}$.

Ans: _____

18. Find the value of 203.9 x 60.

Ans: _____

19. Express 20 km 8 m in metres.

Ans: _____m

(Go on to the next page)

20. Bala earned $1 530 in March and $3 050 in April. What was the average amount Bala earned in the two months?

Ans: $ _____

21.

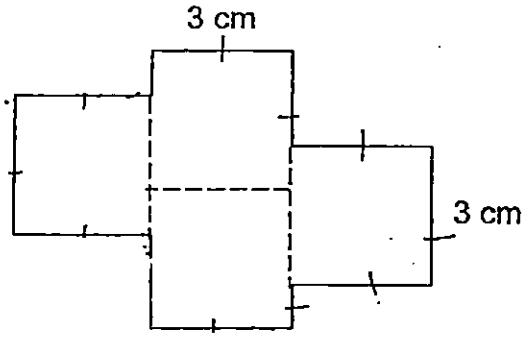

The figure below is made up of 4 identical squares with each side measuring 3 cm. Find the perimeter of the figure.

Ans: _____ cm

22.

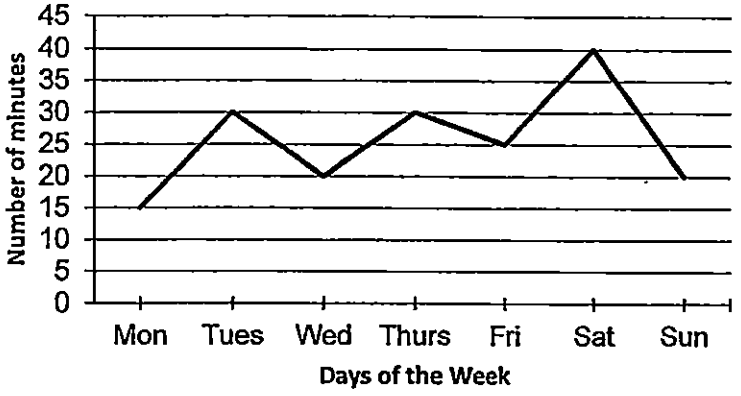

The graph below shows the number of minutes James took to do his Mathematics homework last week. What was the total number of hours he took to do his Mathematics homework last week?

Ans: _____ h

(Go on to the next page)

23.

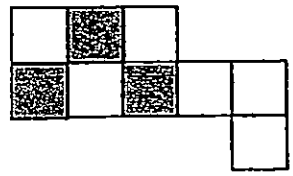

How many more squares must be shaded so that $\frac{2}{3}$ of the figure would be shaded?

Ans: _____

24.

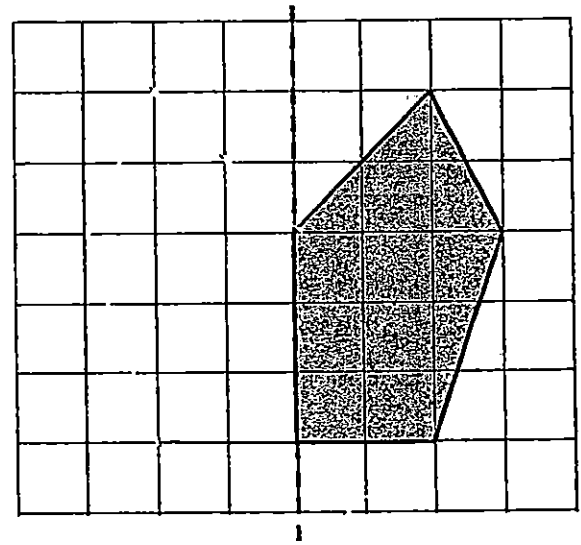

Complete the figure using the dotted line as the line of symmetry.

25. The side of 1 small square (not drawn to scale) is 1 cm.

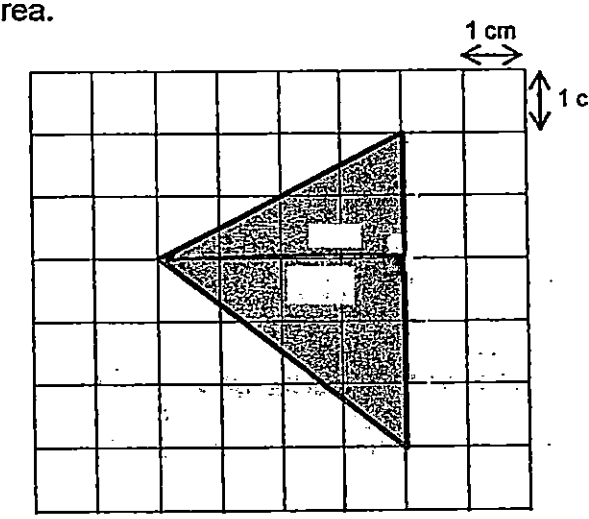

Find the shaded area.

Ans: _____ cm^2

(Go on to the next page)

Questions **26** to **30** carry 2 marks each. Show your workings clearly in the space provided for each question and write your answers in the spaces provided. For questions which require units, give your answers in the units stated.

(10 marks)

26. Divide 8080 by 7. What is the remainder?

Ans: _____

27. What are the third and fourth common multiples of 6 and 8?

Ans: _____ **and** _____

28.

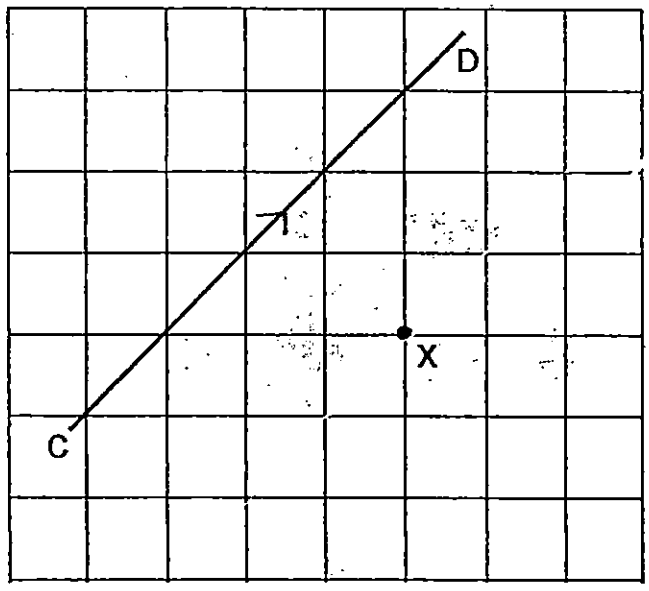

In the space below, the straight line CD and the point X is given. Draw a line parallel to the line CD through the point X.

(Go on to the next page)

29. John jogged 3 km from his house to school. His classmate Mary jogged $\frac{3}{8}$ km less than he did. What was the total distance John and Mary jogged? Give your answer in the simplest form.

Ans: _____km

30. Boston bought $\frac{5}{9}\ell$ of paint to paint his bedroom and kitchen. He used $\frac{3}{5}$ of the paint for his bedroom. After using the remaining paint, he needed another $\frac{2}{3}\ell$ to paint his kitchen. How much paint did he use to paint his kitchen? Give your answer in the simplest form.

Ans: _____ ℓ

End of Booklet B

Rosyth School
First Semestral Assessment 2015
Primary 5 Mathematics

Name: _____ Register No. _____

Class: Pr 5 -_____

Date: 12th May 2015 Parent's Signature: _____

Time: 1 h 40 min

PAPER 2

Instructions to Pupils:

1. Do not open this booklet until you are told to do so.
2. Follow all instructions carefully.
3. **Show your workings clearly** as marks are awarded for correct working.
4. Write your answers in this booklet.
5. You are allowed to use a calculator.
6. Answer all questions.

Questions	Maximum Mark	Marks Obtained
Q 1 to 5	10	
Q 6 to 18	50	

Section	Maximum Mark	Marks Obtained
Paper 1	40	
Paper 2	60	
Total	100	

*** This booklet consists of 17 pages (including this cover page)**

Questions **1** to **5** carry 2 marks each. Show your working clearly in the space provided for each question and write your answers in the spaces provided. For questions which require units, give your answers in the units stated.

(10 marks)

---

1. Peter packed marbles of different colours in plastic bags. Each bag contained 15 red marbles, 18 blue marbles and 14 green marbles. He packed 56 bags. What was the total number of marbles he packed?

Ans: _____

2. James has $\frac{2}{5}$ as many pencils as Dorothy and $\frac{2}{3}$ as many pencils as Tim. They have a total of 120 pencils. How many pencils does James have?

Ans: _____

(Go on to the next page)

3.

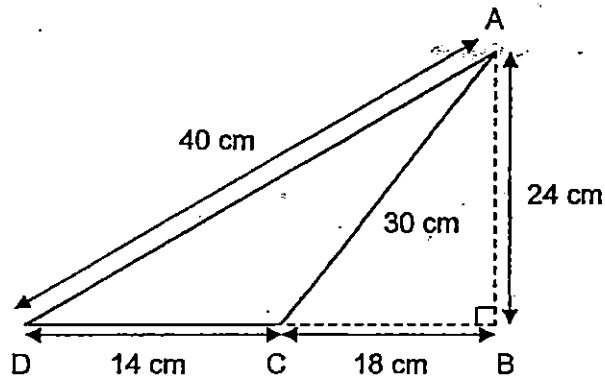

Find the area of triangle ACD.

Ans: _____ cm^2

4. Mrs Lim's family ate a total of $\frac{8}{9}$ kg of rice in November and December. The amount of rice eaten in December was twice as much as the amount eaten in November. How much rice did Mrs Lim's family eat in December?

Ans: _____ kg

(Go on to the next page)

5. Alan, Bala and Caili scored an average of 85 marks. Alan scored 3 marks more than Bala and 6 marks less than Caili. How many marks did Caili score?

Ans: _____

(Go on to the next page)

Questions **6** to **18**, show your working clearly in the space provided for each question and write your answers in the spaces provided. The number of marks available is shown in brackets [ ] at the end of each question or part-question.

(50 marks)

---

6. The table below shows the charges for parking at a public car park.

Time	Parking Charges
7.00 a.m. to 6.00 p.m.	$2.00 per hour
6.00 p.m. to 10.00 p.m.	$1.50 per hour or part thereof
10.00 p.m. to 7.00 a.m.	$3.00 per entry

Mrs Brown parked her car at the car park from 5.00 p.m. to 8.10 p.m. How much did she pay to park her car?

Ans: _____ [3m]

(Go on to the next page)

7.

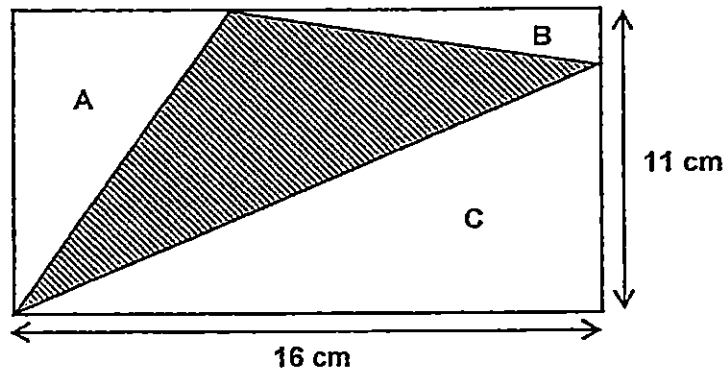

The figure below shows four triangles within a rectangle. The total area of A and B is $\frac{2}{3}$ the area of C. The area of C is 57 cm^2. What is the area of the shaded triangle?
(The figure is not drawn to scale)

Ans: _____ [4m]

(Go on to the next page)

8. The average age of 15 participants in a baking class was 39 years. When 3 students left the class, the average age of the remaining students became ~~58~~ 36 years. If the 3 students were of the same age, what was the age of 1 student who left the class?

Ans:_____ [3m]

(Go on to the next page)

9.

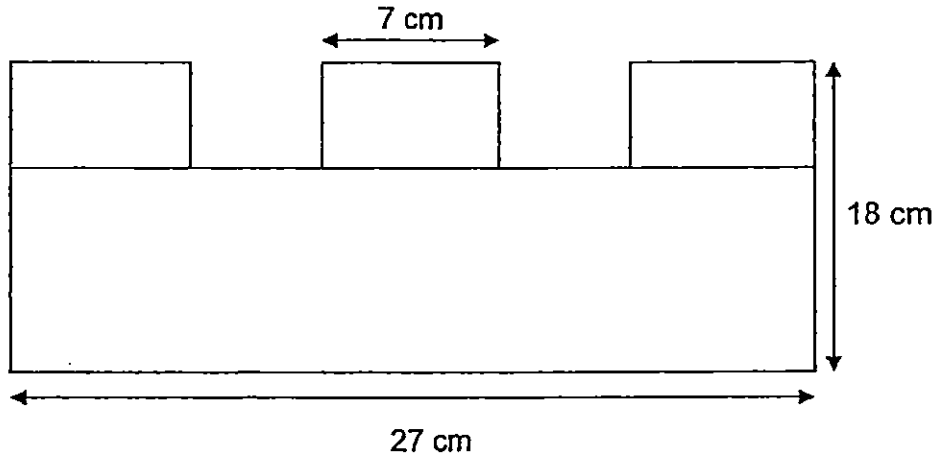

The figure below is made up of 3 identical small rectangles and 1 large rectangle. The breadth of the large rectangle is twice the breadth of the small rectangle.
Find the area of the figure.

Ans: _____ [4m]

(Go on to the next page)

10. Susan bought $\frac{1}{4}$ of the chocolates at a stall. She gave the stall owner \$150 and got \$42 change back. Each chocolate costs \$6. How many chocolates did the stall owner have at first?

Ans: _____ [3m]

(Go on to the next page)

11. A crate contained apples and pears. There were 29 more apples than pears at first. After $\frac{1}{3}$ of the apples were removed from the crate, there were 5 more apples than pears. What was the total number of apples and pears in the crate at first?

Ans: _____ .[3m]

(Go on to the next page)

12. Tank A contained 755 litres of water. Tank B contained 170 litres of water. After an equal amount of water was poured into each tank, Tank A had four times as much water as Tank B.

a) How much water was poured into each tank?

b) What was the total amount of water in Tank A and Tank B in the end?

Ans: a) _____ [3m]

b) _____ [1m]

(Go on to the next page)

13. Andy and Billy each had some sweets. If Andy gave 23 sweets to Billy, they would have the same number of sweets. If Billy gave 7 sweets to Andy, Andy would have 5 times as many sweets as Billy.

a) How many sweets did Andy have?

b) How many sweets did Billy have?

Ans:a) _____ [3m]

b) _____ [1m]

(Go on to the next page)

14. John had some green, red and black beans in his container. $\frac{3}{7}$ of the beans were red. $\frac{4}{5}$ of the remainder was green and the rest were black. There were 44 more red beans than black beans.

a) How many beans did John have altogether?

b) How many more green beans than black beans were there in the container?

Ans: a)_____ [3m]

b)_____ [2m]

(Go on to the next page)

15. Ahmad bought some books at an average price of $3.50 each. He bought another 2 books at $6 each and the average price became $4. How many books did he buy altogether?

Ans: _____ [3m]

(Go on to the next page)

16. During a concert break, $\frac{3}{8}$ of the children and $\frac{4}{7}$ of the adults left the hall. The number of children and the number of adults who remained in the hall was equal. 1080 children remained in the hall. What was the total number of adults and children who attended the concert?

Ans: _____ [4m]

(Go on to the next page)

17. Daniel had a sum of money. If he bought 6 files, he would be left with $12.60. If he bought 23 pens, he would be short of $2.80. A file costs twice as much as a pen. What is the maximum number of files Daniel can buy if he wants to buy an equal number of files and pens?

Ans _____ [5m]

(Go on to the next page)

18. Joel bought 5 pairs of shorts and spent the same amount of money on 7 T-shirts. Each pair of shorts cost $12 more than each T-shirt

a) What was the cost of 1 T-shirt?

b) How much money did Joel spend altogether?

Ans: a)_____. [3m]

b)_____. [2m]

End of Paper

Primary School Test Paper Singapore

Save Your Money, Save Your Time, No More Worries

Powered by www.testpaper.biz

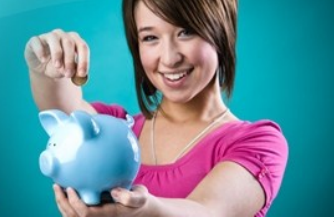

EXAM PAPER 2015
LEVEL : PRIMARY 5
SCHOOL : ROSYTH SCHOOL
SUBJECT : MATHS
TERM : SA1

Q1	Q2	Q3	Q4	Q5	Q6	Q7	Q8	Q9	Q10
2	1	3	4	1	3	2	2	4	1
Q11	Q12	Q13	Q14	Q15					
1	4	3	4	3					

Q16. 9282
Q17. $\frac{35}{36}$
Q18. 12234
Q19. 20008m
Q20. \$2290 → \$1530 +\$3050=. 4580, \$4580 ÷ 2 = \$2290
Q21. 30cm → 10 x 3 cm = 30cm
Q22. 3hr → 15+30+20+30+25+40+20=180min.
Q23. 3 → 9÷3 = 3 , 3 x 2 = 6 , 6 – 3 = 3.
Q24.

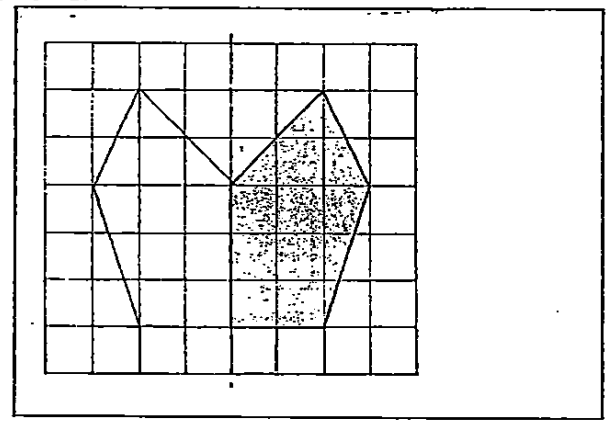

SEE PICTURE

Q25. 10cm ² → ½ x 5 x 4 = 10
Q26. 2. → 8080 ÷ 7 =1154r2
Q27.72 and 96
Multiples of 6 → 6,12,18,24,30,36,42,48,54,60.....
Multiples of 8 → 8,16,24,32,40,48,56,64,72,80.....
24 x 3 = 72, 24 x 4= 96

Q28.

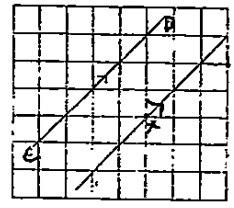

SEE PICTURE

Q29. $5\frac{5}{8}$km → $3-\frac{3}{8}=2\frac{5}{8}$(M) , $3+2\frac{5}{8}=5\frac{5}{8}$ $(J+M)$
Q30. $\frac{8}{9}litre$ → $\frac{2}{9}\ell+\frac{2}{3}\ell=\frac{2}{9}\ell+\frac{6}{9}\ell=\frac{8}{9}\ell$

Q1. 2632 → 15+18 +14=47 (no. of marbles in each bag) , 56 x 47=2632

Q2. 24 → 10U → 120, U→120÷10=12, 2U → 12 X 2 = 24

Q3. 168cm² → A → ½ x B X H , ½ x 14 x 24 = 168 (Area of Δ ACD)

Get PSJ Private Tutor to Guide you through Exams Now!
Contact www.privatetutor.com.sg

Q4. $\frac{16}{27}kg \rightarrow 3U \rightarrow \frac{8}{9}$, $U \rightarrow \frac{8}{9} \div 3 = \frac{8}{9} X \frac{1}{3} = \frac{8}{27}$, $2U \rightarrow \frac{8}{27} X 2 = \frac{16}{27}$

Q5. 90 → 85 x 3 = 255 (total marks) → 3U→255−3−3−6=243, U→243÷3=81, 81 +3+6=90 (C)

Q6.

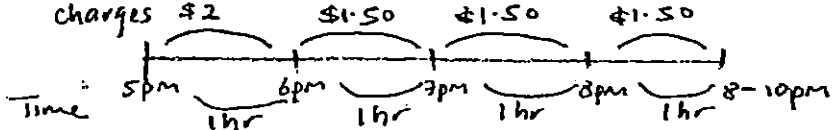

\$6.50 → \$2 +\$1.50 +\$1.50 = \$6.50

Q7. 81cm² → Area of C → 57cm², 57cm²÷3=19cm, 19cm²x2 =38cm²(area of A & B), 57cm²+38cm²=95cm² (Area of A+B+C), Total area → 11cm x 16cm =176cm², shaded area → 176cm² – 95cm2 = 81cm²

Q8. 51 → 15 X 39 =585, 15−3=12, 12 X 36 =432, 585 – 432 =153, 153 ÷ 3 = 51

Q9. 450cm² → 3U →18, 1U →6, 1 small rect. → 7x 6 = 42, 3 small rect. → 42 x3 = 136
1 big rect → 27 X 12 = 324, Total → 126 + 324 = 450

Q10. 72 → \$150 – \$42= \$108, \$108 ÷ \$6 = 18 of chocolates, $\frac{4}{4}$ → 72 chocolates

Q11. 115 → 29−5=24, $\frac{1}{3}$ → 24, $\frac{3}{3}$ → 24 x 3 = 72 (no. of apples at first), 72 – 79 = 43 (no. of pears at first), 72 + 43 =115 (total no. of A + P at first)

Q12.a. 25 litre Q12b. 975 litre
755 litre → 170 litre = 585litre, 3U →585 litre, U →585 ÷ 3 = 195litre, 195 – 170 = 25
4U →195 X 4 = 780 (Amt. of water in Tank A in the end), 780 + 195 = 975

Q13a. 68 Q13b. 22
23 x 2 = 46, 4U→7+46+7=60, U→60÷4=15, 15+7+46=68 (Andy), 15+7=22 (Billy)

Q14a. 140 Q14b.48
$\frac{15}{35} - \frac{4}{35} = \frac{11}{35}$, 11U →44, U→44÷11=4,
35U→35X4=140 (a), $\frac{16}{35} - \frac{4}{35} = \frac{12}{35}$, 12U →12x4 = 48 (b)

Q15. 10 → 6−2 = 2 (excess), 4 –3.50=0.50 (diff. between old and new average),
→ (2 x 2) ÷ 0.50=8, 8 + 2= 10

Q16. 4248 → $\frac{5}{8}$ of C = $\frac{3}{7}$ of A, $\frac{15}{24}$ *of C* = $\frac{15}{35}$ *of A*, 15*U* → 1080, *U* → 1080 ÷ 15 = 72,
(A+C) 24 + 35 = 59, 59U → 72 x 59= 4248

Q17. 7 → 2P=1F,12P=6F,23−12=11,11P→\$12.60 +\$2.80=\$15.40, P→\$15.40÷11=1.40,
2P→1.40X2=2.80, F→2.80,6F→2.80X6=16.80,16.80+12.60=29.40(money had at first)
1.40+2.80=4.20(cost of 1 set), 29.40÷4.20=71, 7x1=7

Q18a. \$30 Q18b. \$420
5S = 7TS, S–\$12 =TS,
1S→1U+12,1TS→1U,5S→5U+\$60,7TS→7U,5U+\$60=7U,\$60=2U,U=\$30 (a),
7u=30x7=210,210+210=\$420 (b)

THE END