ROSYTH SCHOOL
MATHEMATICS
PRIMARY 2
TOPICAL TEST 3
2015

Total ____ / 30

Name: _____

Class: Pr 2-_____ Register No. ____ Duration: 40 minutes

Date: 3rd August 2015

Instructions to Pupils:

1. Do not open this booklet until you are told to do so.
2. Follow all instructions carefully.
3. This paper consists of 3 parts, Sections A, B and C.
4. ANSWER ALL THE QUESTIONS.
5. Check all answers carefully.

	Maximum	Marks Obtained
Section A	10	
Section B	12	
Section C	8	
Total	30	

* This paper consists of 8 pages altogether.

This paper is not to be reproduced in part or whole without the permission of the Principal.

SECTION A (5 x 2 marks)

Choose the correct answer and write its number in the brackets provided.

1. The slice of watermelon costs _____.

   (1) 20¢

   (2) 30¢

   (3) 50¢

   (4) 70¢

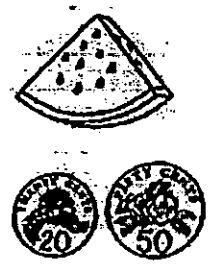

( )

2. Annie spends _____ on food.

   (1) $1.15

   (2) $2

   (3) $5.15

   (4) $4

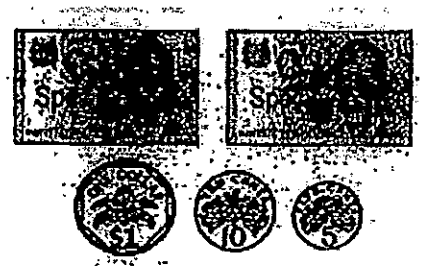

( )

3. $14.60 is fourteen dollars and _____ cents.

   (1) fourteen

   (2) forty-six

   (3) forty

   (4) sixty

( )

4. $8 and _____ make $10.

(1) $10

(2) $2

(3) $3

(4) $4 ( )

5.

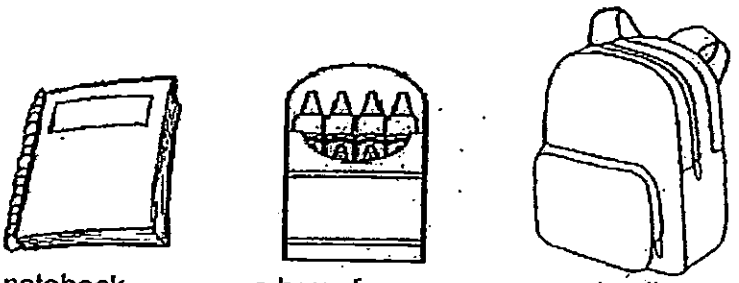

Study the items below and answer the following question.

notebook $3

a box of crayon $5

schoolbag $17

The total price of the notebook and schoolbag is _____.

(1) $8

(2) $14

(3) $20

(4) $25 ( )

SECTION B (6 x 2 marks)

Read the questions carefully. Write your answer in the space provided.

Show ALL your workings clearly.

6. Fill in the boxes with the correct answer.

(a) $3.05 = [ ] dollars [ ] cents

(b) $61.40 = [ ] dollars [ ] cents

7.

(a) $1 = [ ] cents

(b) [$] = 390 cents

8.

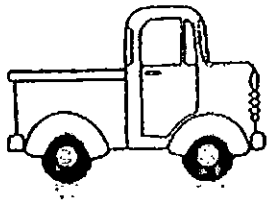

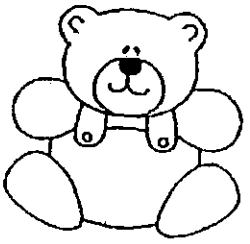

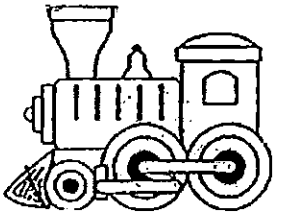

Circle the most expensive toy.

toy truck

$26.00

teddy bear

$19.50

toy train

$32.30

9.

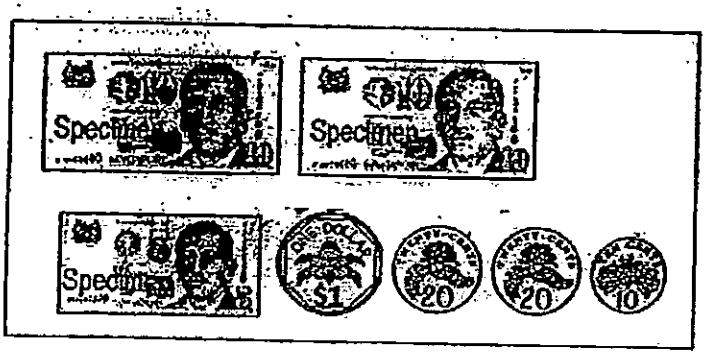

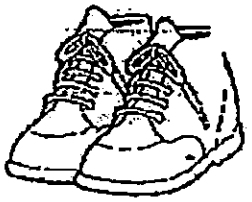

Fill in the box with the correct amount of money.

$

10.

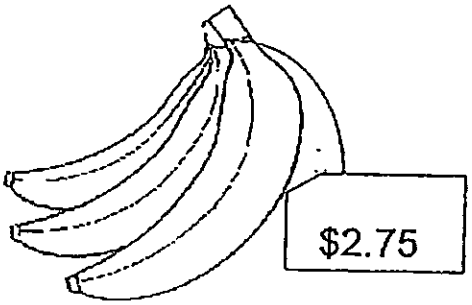

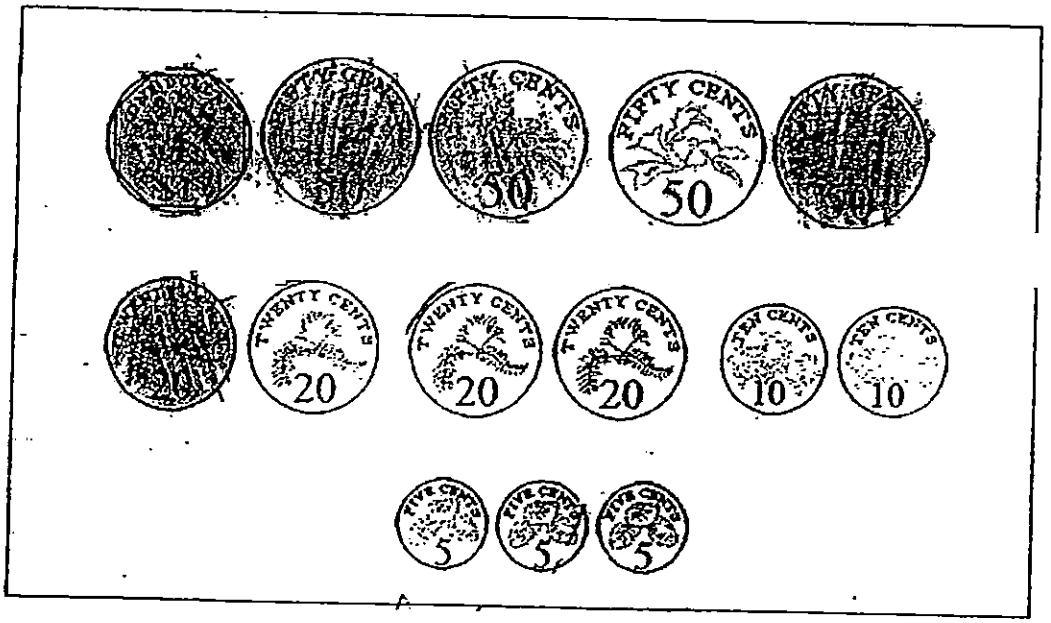

Colour the correct amount of money.

11.

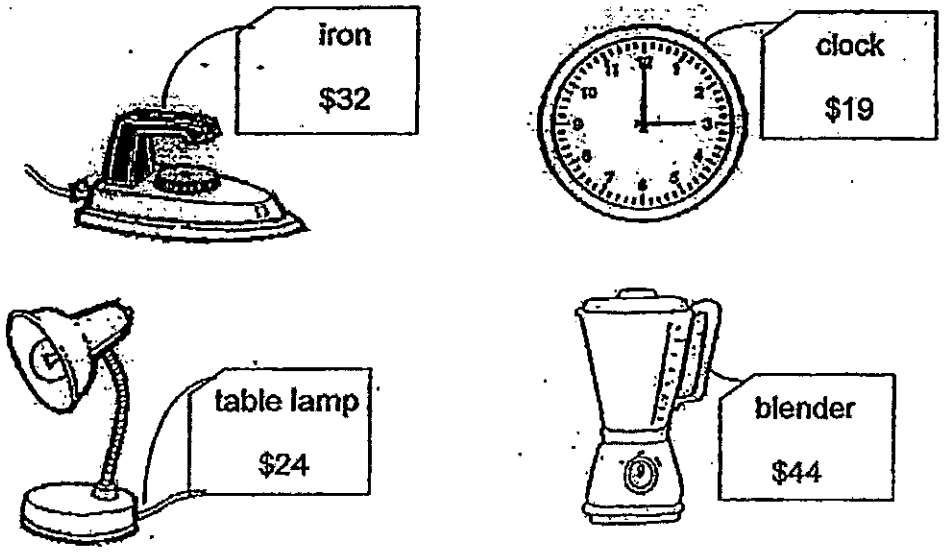

Study the pictures below.
Then answer Q11 (a) and (b).

(a) Mrs Lee bought the iron and table lamp.
How much did she pay for them?

$

(b) How much more would Mdm Siti spend if she bought the iron and clock as compared to buying the blender only?

$

SECTION C (2 x 4 marks)

Read the questions carefully. Show all your workings, equations and word statements clearly.

Working

12. Rani bought 5 sheets of stickers and 1 box of paint.
A sheet of stickers costs $5 and a box of paint costs $7.

(a) How much did she have to pay altogether?

(b) She gave the cashier $50.
How much change did she receive?

13.

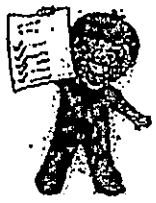

3 boxes of cupcakes cost $18.

(a) How much does one box of cupcakes cost?

Working

(b) How much do 10 such boxes of cupcakes cost?

End of paper

Have you checked your work?

Primary School Test Paper Singapore
Save Your Money, Save Your Time, No More Worries
Powered by www.testpaper.biz

EXAM PAPER 2015

SCHOOL : ROSYTH SCHOOL

SUBJECT : P2 MATHEMATICS

TERM : CA2

Q1	Q2	Q3	Q4	Q5
4	3	4	2	3

6) a) $3.05 = 3 dollars 5 cents

b) $61.40 = 61 dollars and 40 cents

7) a) $1 = 100 cents

b) $3.90 = 390 cents

8) circle : toy train

9) $26.50

10)

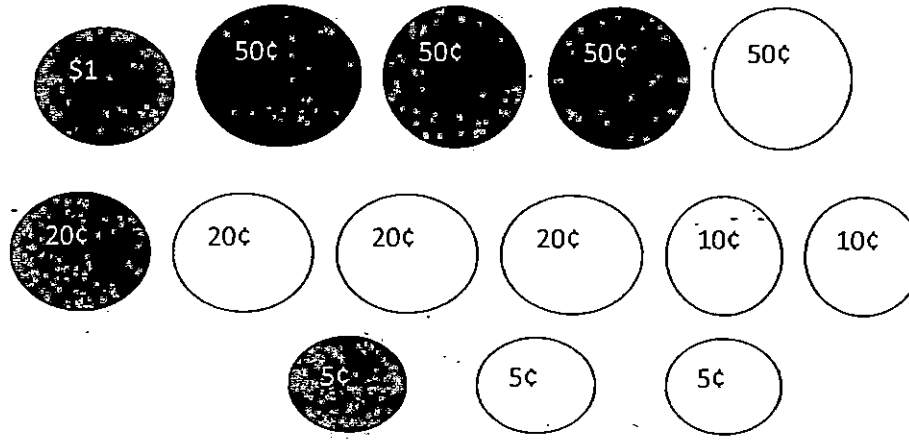

Get PSJ Private Tutor to Guide you through Exams Now!
Contact www.privatetutor.com.sg

11) a) \$32 + \$24 = <u>\$56</u>

b) \$32 + \$19 = \$51

\$51 - \$44 = <u>\$7</u>

12) a) 5 x \$5 = \$25

\$25 + \$7 = <u>\$32</u>

b) \$50 - \$32 = <u>\$18</u>

13) a) \$18 ÷ 3 = <u>\$6</u>

b) 10 x \$6 = <u>\$60</u>