Nan Hua Primary School
Primary 2 Mathematics
Term 1 Review (Unit 1 – 2)

Name: _____ ( ) Class: Primary 2 ( )

Date: _____ Marks: ____ / 20

Duration: 30 minutes

Parent's Signature: _____

A. Fill in the boxes with the correct answers. (1 m each)

1. Write **three hundred and eighty-nine** in numerals. [ ]

2. 200 + [ ] tens + 15 ones = 275

3. Arrange these numbers in order.
Begin with the smallest number.

255 , 172 , 249

[ ] , [ ] , [ ]
smallest

4. What number is 10 less than 506?

The number is [ ] .

5. 734 + 142 = [ ]

6. 877 − 406 = ☐

7. 458 + 293 = ☐

8. 535 − 189 = ☐

9. You are given the three number cards below.

5	3	4

Arrange these cards to form the greatest number that is **less than 500**.

The greatest number is ☐

10. There are ☐ **even numbers** from 135 to 147.

B. Fill in the boxes with the correct answers. (2 m each)

11.

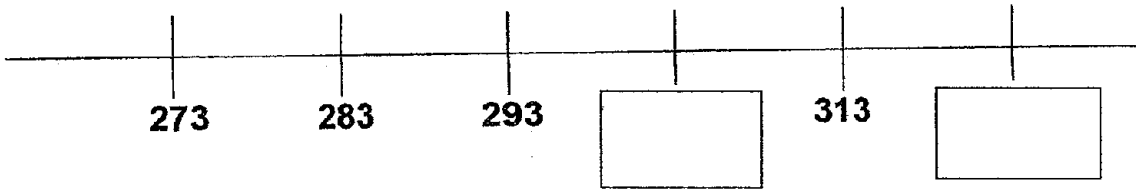

What are the 2 missing numbers?

12. ☐ − 339 = 474

C. **Read the following word problems carefully.**
Show your equations, workings and models clearly.
Complete the answer statements. (3 m each)

13. Darren has 135 stickers.
Mary gives him another 48 stickers.
How many stickers does Darren have now?

Darren has [ ] stickers now.

14.

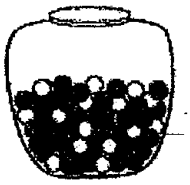

Andy has 546 marbles.
He has 167 more marbles than Jane.
How many marbles does Jane have?

Jane has [ ] marbles.