ROSYTH SCHOOL
2018 HOLISTIC ASSESSMENT 3
MATHEMATICS
PRIMARY 2

Total ____ / 40

Name: _____

Class: Pr 2-_____ Register No. ____ Duration: **50 minutes**

Date: 24th August 2018 Parent's Signature: _____

Instructions to Pupils:
1. Do not open this booklet until you are told to do so.
2. Follow all instructions carefully.
3. This paper consists of 3 parts, Sections A, B and C.
4. ANSWER ALL THE QUESTIONS.
5. Check all answers carefully.

	Maximum	Marks Obtained
Section A	**12**	
Section B	**16**	
Section C	**12**	
Total	**40**	

* This paper consists of 11 printed pages altogether.

This paper is not to be reproduced in part or whole without the permission of the Principal.

SECTION A (6 x 2 marks)
Choose the correct answer and write its number in the brackets provided.

1. 4 threes = _____

   (1) 7

   (2) 12

   (3) 43

   (4) 4 ( )

2.

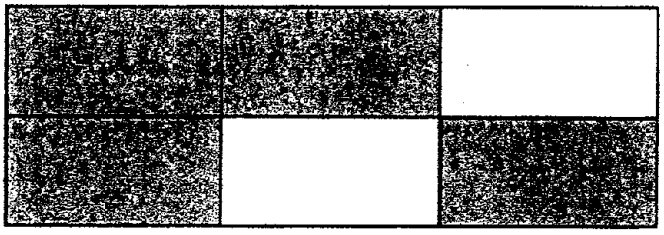

What fraction of the figure shown below is shaded?

   (1) $\frac{2}{4}$

   (2) $\frac{2}{6}$

   (3) $\frac{4}{6}$

   (4) $\frac{6}{6}$ ( )

---

3. 24 ÷ 3 =_____

(1) 6

(2) 7

(3) 8

(4) 9 ( )

4.

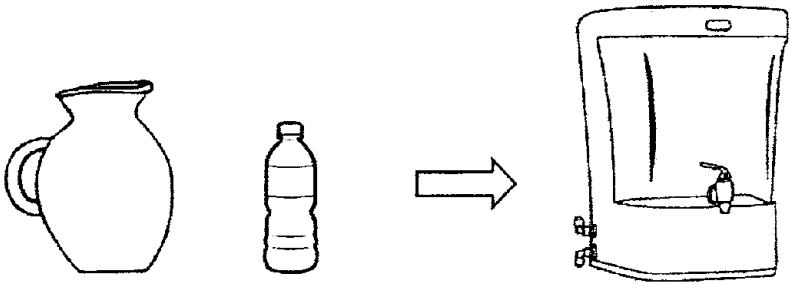

Ali mixed 5ℓ of water and another 2ℓ of syrup to make a drink. How many litres of drink did he make?

5ℓ 2ℓ ?

(1) 5 ℓ

(2) 2 ℓ

(3) 3 ℓ

(4) 7 ℓ ( )

5.

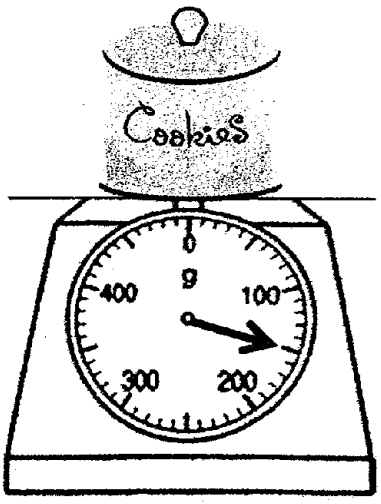

The mass of the tin of cookies is _____g.

(1) 105

(2) 110

(3) 115

(4) 150 ( )

6.

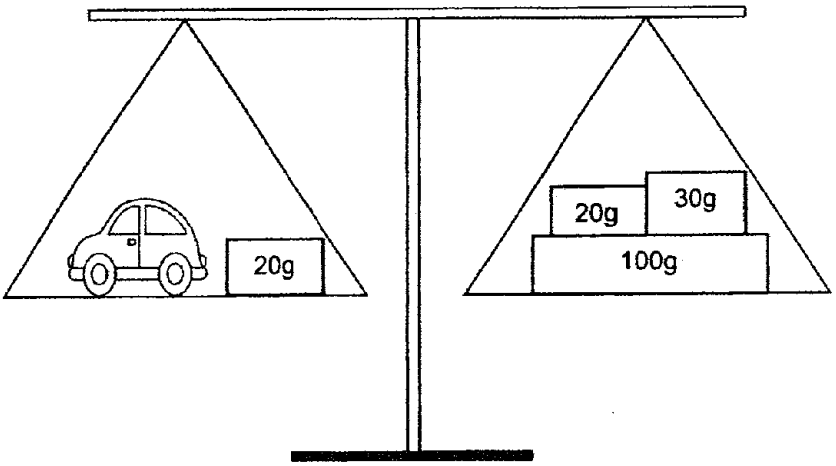

The mass of the toy car is _____g.

(1) 20

(2) 30

(3) 100

(4) 130 ( )

<u>SECTION B</u> (8 x 2 marks)

Read the questions carefully. Write your answer in the box provided.

Show ALL your workings clearly.

7. 9 groups of 4 = [ ]

Ans:

8.

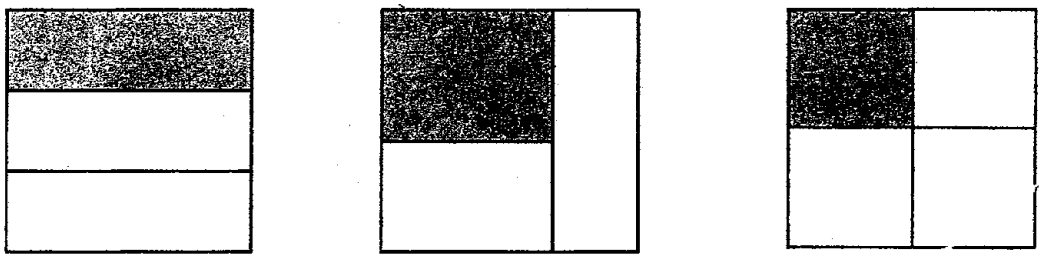

Circle the figure that is $\frac{1}{3}$ shaded.

9. Find the sum of 367 and 422.

Ans:

10. $\frac{2}{5}$ and $\square$ make 1 whole.

Ans:

11.

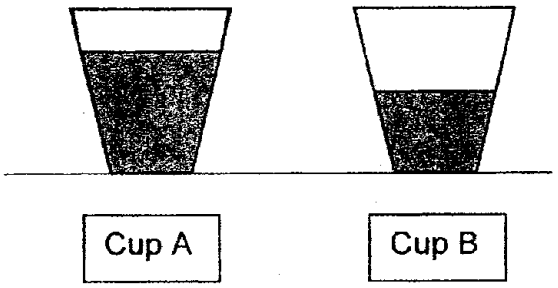

Circle the cup that has a larger volume of water.

12. Jayne had 76 stickers.

She gave 48 stickers to her sister.

How many stickers did she have left?

Ans:

13.

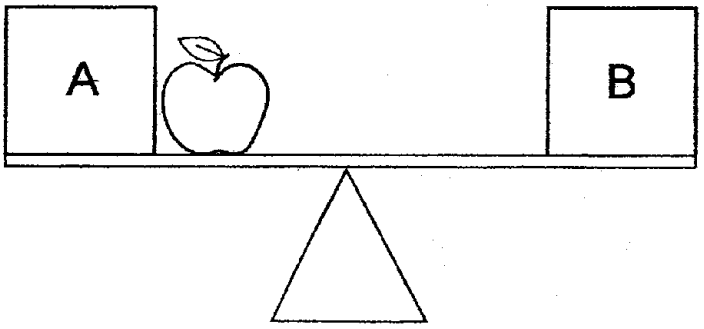

Box [ ] is heavier than Box [ ].

14.

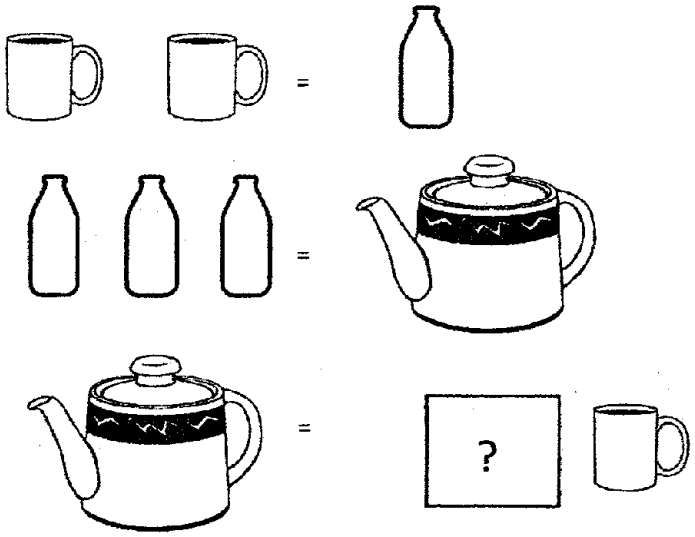

1 pot can fill [ ] 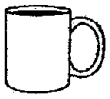 fully.

SECTION C (3 x 4 marks)

Read the questions carefully.

Show all your number equations, workings and word statements clearly.

15. Nancy baked 28 cupcakes.

She packed them equally into 4 boxes.

(a) How many cupcakes were there in each box?

(b) How many cupcakes were there in 3 boxes?

Working

(a)

(b)

16. The total mass of a stapler and a pencil box is 600g.

The stapler is 260g.

(a) What is the mass of the pencil box?

(b) What is the difference in mass between the pencil box and stapler?

Working

(a)

(b)

17. Andrew had some marbles at first.

He bought 35 marbles.

He then gave 110 marbles to his friend.

He had 145 marbles left.

How many marbles did he have at first?

Working

End of paper
Have you checked your work?

ANSWER KEY

YEAR : 2018
LEVEL : PRIMARY 2
SCHOOL : ROSYTH SCHOOL
SUBJECT : MATHEMATICS
TERM : TOPICAL TEST 1 , HOLISTIC ASSESSMENT 2 , HOLISTIC ASSESSMENT 3

TOPICAL TEST 1
SECTION A

Q1	Q2	Q3	Q4	Q5
4	1	2	3	2

SECTION B
Q6) 790
Q7) 60
Q8)

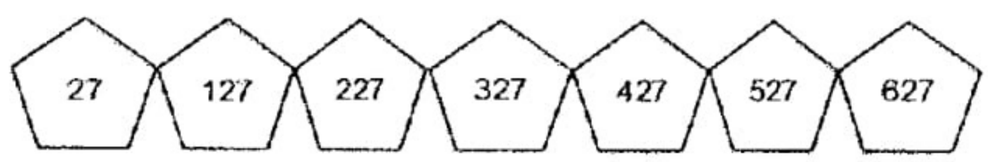

Q9) 408
Q10) 762
Q11) 418
Q12)

```
  636
- 324
-----
  312
-----
```

Q13) The two numbers are 516 and 284
Q14) 701
Q15) 395

HOLISTIC ASSESSMENT 2

Q1	Q2	Q3	Q4	Q5	Q6
4	1	2	4	2	4

Q7) There are 3 groups of 5 .
Q8) 313
Q9)

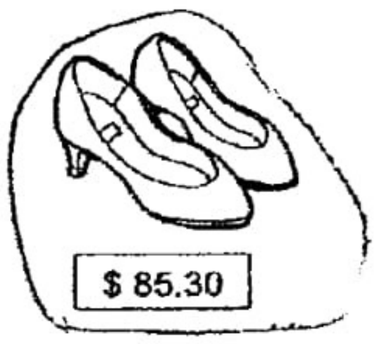

Q10) 3
Q11) 15
Q12) 20
Q13) 9 cm
Q14) 7 cm

SECTION C
Q15a) ($51)
93 – 42 = 51
b) ($144)
51 + 93 = 144

Q16a) (174)
320 – 146 = 174
b) (28)
174 – 146 = 28

Q17)a) (40)
10 × 4 = 40
b) (8)
40 ÷ 5 = 8

HOLISTIC ASSESSMENT 3

Q1	Q2	Q3	Q4	Q5	Q6
2	3	3	4	4	4

SECTION B

Q7) 36

Q8)

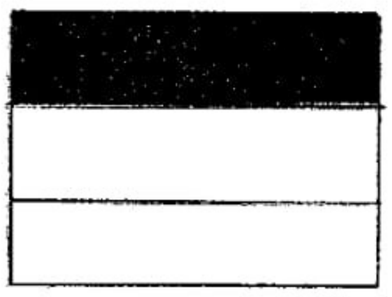

Q9) 789

Q10) $\frac{3}{5}$

Q11) Cup A

Q12) 28

Q13) Box B is heavier than Box A

Q14) 6

SECTION C

Q15)a) (7)

$28 \div 4 = 7$

b) (21)

$7 \times 3 = 21$

Q16)a) (340 g)

600 – 260 = 340

b) (80g)

340 – 260 = 80

Q17) (220)

145 + 110 = 255

255 – 35 = 220

THE END