Name:	Index No.:	Class:

PRESBYTERIAN HIGH SCHOOL

MATHEMATICS
PAPER ONE **4048/01**

11 August 2022 Thursday 2 hours

PRESBYTERIAN HIGH SCHOOL PRESBYTERIAN HIGH SCHOOL PRESBYTERIAN HIGH SCHOOL PRESBYTERIAN HIGH SCHOOL
PRESBYTERIAN HIGH SCHOOL PRESBYTERIAN HIGH SCHOOL PRESBYTERIAN HIGH SCHOOL PRESBYTERIAN HIGH SCHOOL
PRESBYTERIAN HIGH SCHOOL PRESBYTERIAN HIGH SCHOOL PRESBYTERIAN HIGH SCHOOL PRESBYTERIAN HIGH SCHOOL
PRESBYTERIAN HIGH SCHOOL PRESBYTERIAN HIGH SCHOOL PRESBYTERIAN HIGH SCHOOL PRESBYTERIAN HIGH SCHOOL
PRESBYTERIAN HIGH SCHOOL PRESBYTERIAN HIGH SCHOOL PRESBYTERIAN HIGH SCHOOL PRESBYTERIAN HIGH SCHOOL

SECONDARY FOUR EXPRESS/ FIVE NORMAL
PRELIMINARY EXAMINATIONS

DO NOT OPEN THIS QUESTION PAPER UNTIL YOU ARE TOLD TO DO SO.
READ THESE INSTRUCTIONS FIRST

Write your name, index number and class on all the spaces provided above.
Write in dark blue or black pen. You may use a soft pencil for any diagrams or graphs.
Do not use staples, paper clips, highlighters, glue or correction fluid.

Answer **all** questions.
If working is needed for any question, it must be shown with the answer.
Omission of essential working will result in loss of marks.
The use of an approved scientific calculator is expected, where appropriate.
If the degree of accuracy is not specified in the question, and if the answer is not exact, give the answer to three significant figures. Give answers in degrees to one decimal place.
For π, use either your calculator value or 3.142, unless the question requires the answer in terms of π.

The number of marks is given in brackets [ ] at the end of each question or part question.
The total number of marks for this paper is 80.

Note that all the diagrams in this paper are not drawn to scale.

For Examiner's Use				
Category	Accuracy	Symbols	Others	*Marks Deducted*
Question No.				

Total Marks
80

This question paper consists of **19** printed pages (including this cover page) and **1** blank page.

More papers at www.testpapersfree.com

More papers at www.testpapersfree.com

Mathematical Formulae

Compound Interest

$$\text{Total amount} = P\left(1+\frac{r}{100}\right)^n$$

Mensuration

$$\text{Curved surface area of a cone} = \pi r l$$

$$\text{Surface area of a sphere} = 4\pi r^2$$

$$\text{Volume of a cone} = \frac{1}{3}\pi r^2 h$$

$$\text{Volume of a sphere} = \frac{4}{3}\pi r^3$$

$$\text{Area of triangle ABC} = \frac{1}{2}ab\sin C$$

$$\text{Arc length} = r\theta, \text{ where } \theta \text{ is in radians}$$

$$\text{Sector area} = \frac{1}{2}r^2\theta, \text{ where } \theta \text{ is in radians}$$

Trigonometry

$$\frac{a}{\sin A} = \frac{b}{\sin B} = \frac{c}{\sin C}$$

$$a^2 = b^2 + c^2 - 2bc\cos A$$

Statistics

$$\text{Mean} = \frac{\Sigma fx}{\Sigma f}$$

$$\text{Standard deviation} = \sqrt{\frac{\Sigma fx^2}{\Sigma f} - \left(\frac{\Sigma fx}{\Sigma f}\right)^2}$$

More papers at www.testpapersfree.com

Answer **all** the questions.

1 Simplify $7y-5x-2(y+3x)$.

Answer ..... [2]

---

2 Factorise completely $2x^2-50$.

Answer ..... [2]

---

3 **(a)** Write down the fraction(s) that is/are equivalent to $\frac{a}{b}$.

$\frac{b}{a}$ $\qquad$ $\frac{\frac{1}{b}}{\frac{1}{a}}$ $\qquad$ $\frac{a+1}{b+1}$ $\qquad$ $\frac{a^2}{b^2}$

Answer ..... [1]

(b) Given that $p=3q$ and $2q=r$, write down the ratio of $p:q:r$.

Answer ..... : ..... : ..... [1]

More papers at www.testpapersfree.com

4

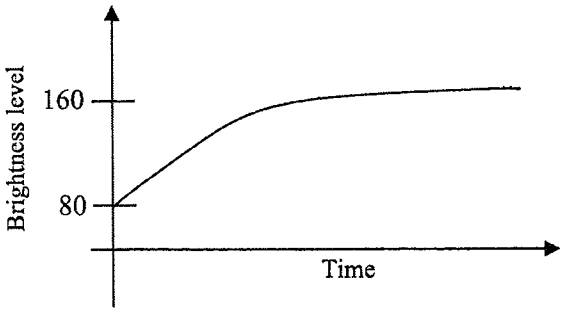

The line graph below in an advertisement shows the brightness of teeth after using Charcoal Brand toothpaste.

Brightness of teeth after using Charcoal Brand toothpaste

The advertisement claims that
'*Your teeth will turn doubly bright after using Charcoal Brand toothpaste for a short time.*'
Do you agree with the claim? Give **two** reasons to support your answer.

Answer .....

.....

..... [2]

---

5 Solve the equation $\frac{3x-5}{4}-\frac{x}{6}=3$.

Answer $x =$ ..... [2]

---

6 A number has exactly eight factors. Two of the factors are 18 and 27. List all the factors of the number.

Answer ..... [2]

More papers at www.testpapersfree.com

7 Alicia has 504 one-centimetre cubes.
She arranges all the cubes into a cuboid.
If the area of the base of the cuboid is a perfect square, find the smallest possible height of the cuboid.

Answer .....cm [2]

---

8 **(a)** Calculate $\frac{11.9^3}{6.43-2.51}$.
Write down the first five digits of your answer.

Answer ..... [1]

(b) Write your answer to **part (a)** correct to 2 significant figures.

Answer ..... [1]

---

9 The following stem and leaf diagram shows the height, in cm, of 10 Secondary Four students.

Stem	Leaf		
14	8	9	
15	4	9	
16	0	2	3
17	0	1	1

Key: 14 | 6 means 146 cm

For the heights, find

(a) the range,

Answer .....cm [1]

(b) the median.

Answer .....cm [1]

More papers at www.testpapersfree.com

10 Given that $81^n \div 9 = 3^{\frac{1}{2}}$, find the value of n.

Answer $n =$ ..... [3]

---

11 Mrs. Mok deposited \$$P$ in GAIN Bank for 3 years.
GAIN Bank pays a compound interest of 1.86% per annum to its depositors.
At the end of 3 years, Mrs. Mok withdrew a total of \$264 211.08. How much interests did Mrs. Mok earn? Give your answer to the nearest cent.

Answer \$ ..... [3]

More papers at www.testpapersfree.com

12

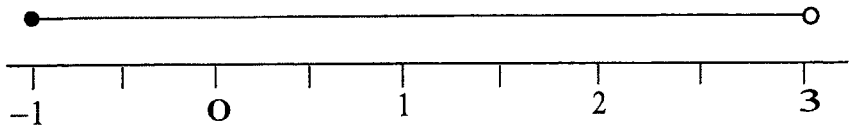

(a) A range of values of x is represented on the number line below.

Write down inequalities that represent this range of values for x.

Answer ..... [1]

(b) Solve the inequality $\frac{x+3}{2} > 5-4x$.

Answer ..... [2]

More papers at www.testpapersfree.com

13

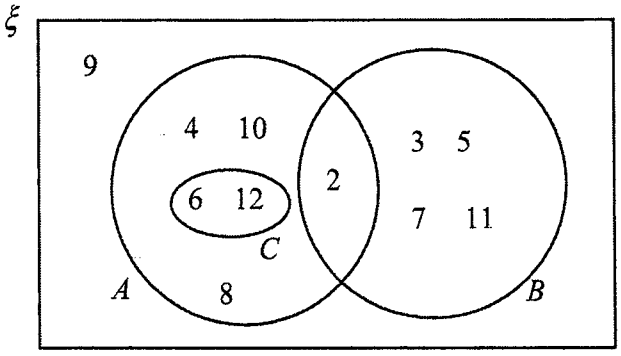

$\xi = \{\text{integers } x : 2 \le x \le 12\}$

The Venn diagram shows the elements of ξ and three sets A, B and C.

Use one of the notations below to complete each statement.

$\not\subset \quad \subset \quad \in \quad \phi \quad \notin$

(a) 9 ..... $(A \cup B)'$ [1]

(b) $\{3, 5\}$ ..... A [1]

(c) $B \cap C =$ ..... [1]

More papers at www.testpapersfree.com

14 y is inversely proportional to x. It is given that $y = 4$ when $x = 4$.

(a) Find an equation connecting x and y.

Answer ..... [1]

(b) Find the percentage change in y when x is increased to 200%.

Answer .....% [2]

15

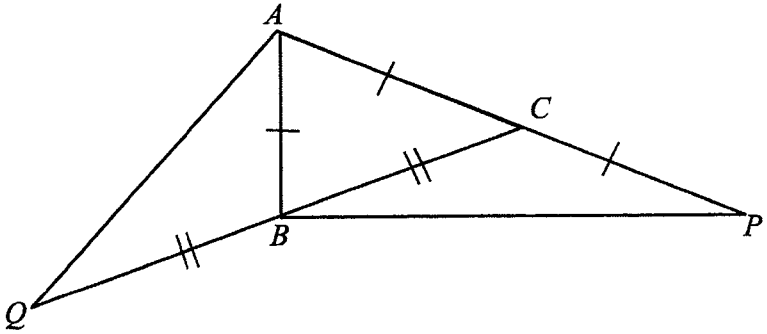

In the diagram, ABC is a triangle in which $AB = AC$.
The side AC is produced to P such that $CP = AC$ and CB is produced to Q such that $QB = BC$.

Show that triangles AQB and PBC are congruent.
Answer

[3]

More papers at www.testpapersfree.com

16 **(a)** Convert 720 m/h into m/s.

Answer .....m/s [1]

(b) A map has a scale of 1 : 500 000.
The bullet train, "Shinkansen", operates on Japan's high-speed railway network at a speed of 320 km/h. It takes 1 hour and 30 minutes to travel from Tokyo to Fukushima.
Find the distance of the Shinkansen track, in cm, on the map between Tokyo and Fukushima.

Answer .....cm [3]

More papers at www.testpapersfree.com

17 **(a)** Express $x^2 - 4x + 5$ in the form $(x-p)^2 + q$.

Answer ..... [2]

(b)

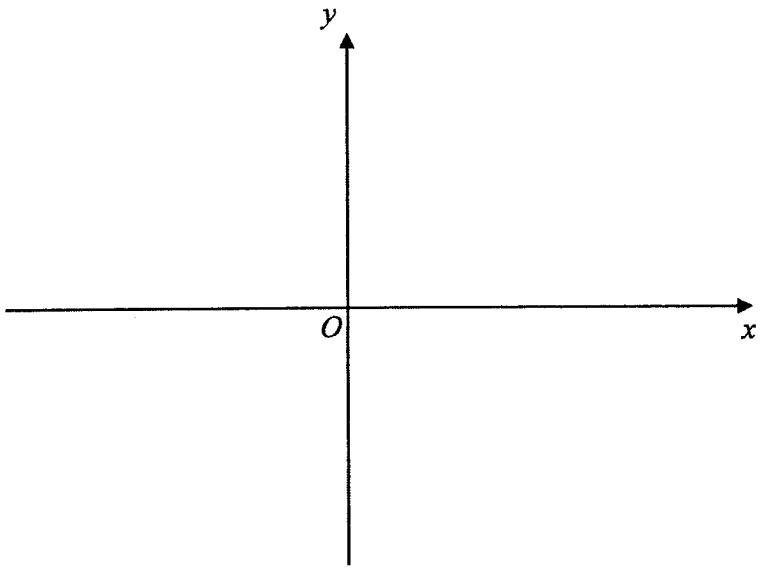

Sketch the graph of $y = x^2 - 4x + 5$ on the axes below.
Indicate clearly on the graph, its turning point and intersection with the y-axis.

Answer

[2]

More papers at www.testpapersfree.com

18 The position vector of point J is $\begin{pmatrix} 2 \\ 3 \end{pmatrix}$.

The point K is the result of translation of the point J by $\begin{pmatrix} 6 \\ -4 \end{pmatrix}$.

(a) Write down the coordinates of point K.

Answer ..... [1]

(b) Find the magnitude of $\overrightarrow{JK}$.

Answer ..... [2]

(c) Given that $\overrightarrow{KN} = \overrightarrow{JK}$, find the coordinates of point N.

Answer ..... [1]

More papers at www.testpapersfree.com

19 **(a)** Simplify $\left(x^6\right)^{-\frac{2}{3}}$ and leave your answer in positive index notation.

Answer ..... [1]

(b) Solve these simultaneous equations.

$$6x - 2y = 19$$
$$8x + 5y = 10$$

Answer $x =$ .....

$y =$ ..... [3]

More papers at www.testpapersfree.com

20

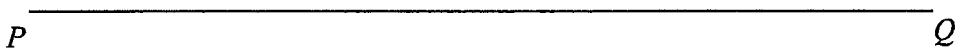

A construction site is in the shape of a quadrilateral $PQRS$, such that $QR = 11$ cm, $\angle PQR = 85^\circ$ and $PS = RS = 9.8$ cm. PQ has been drawn for you.

(a) Construct the quadrilateral $PRQS$. [2]

(b) Construct the perpendicular bisector of PQ. [1]

(c) Construct the bisector of angle PSR. [1]

(d) The letter 'W' is at the intersection of the point where it is equidistant from P and Q, and equidistant from the sides of PS and RS. Mark and label the letter 'W' to indicate its position. [1]

More papers at www.testpapersfree.com

21 The ages of 10 children are given below.

$$9,\ 7,\ 8,\ 9,\ 6,\ x,\ 4,\ 10,\ 7,\ x+2$$

(a) If the mean age is 8 years, show that $x = 9$.

Answer

[1]

(b) Calculate the standard deviation.

Answer ..... [2]

(c) Another 3 children, each of them 8 years in age, were added to the above data set. Without any re-calculations, describe clearly how, the mean and the standard deviation will be affected, if any.

Answer

[2]

More papers at www.testpapersfree.com

22

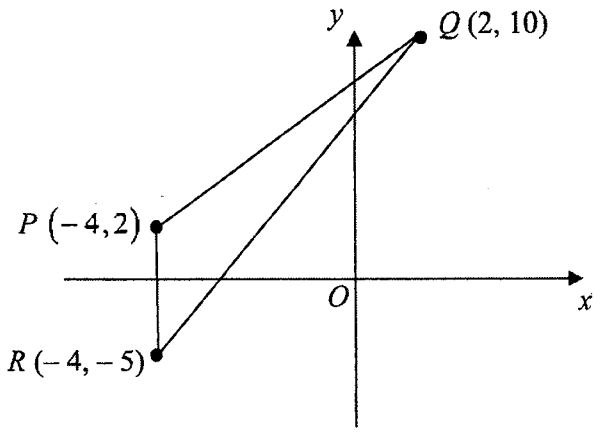

The diagram below shows three points $P(-4,2)$, $Q(2,10)$ and $R(-4,-5)$.

(a) Find the length of PQ.

Answer .....units [1]

(b) Find the exact value of $\cos\angle QPR$.

Answer ..... [1]

(c) Find the area of triangle PQR.

Answer .....sq. units [1]

(d) The line $mx+10y+5=0$ has the same gradient as QR.
Find the value of m.

Answer $m=$..... [3]

More papers at www.testpapersfree.com

23

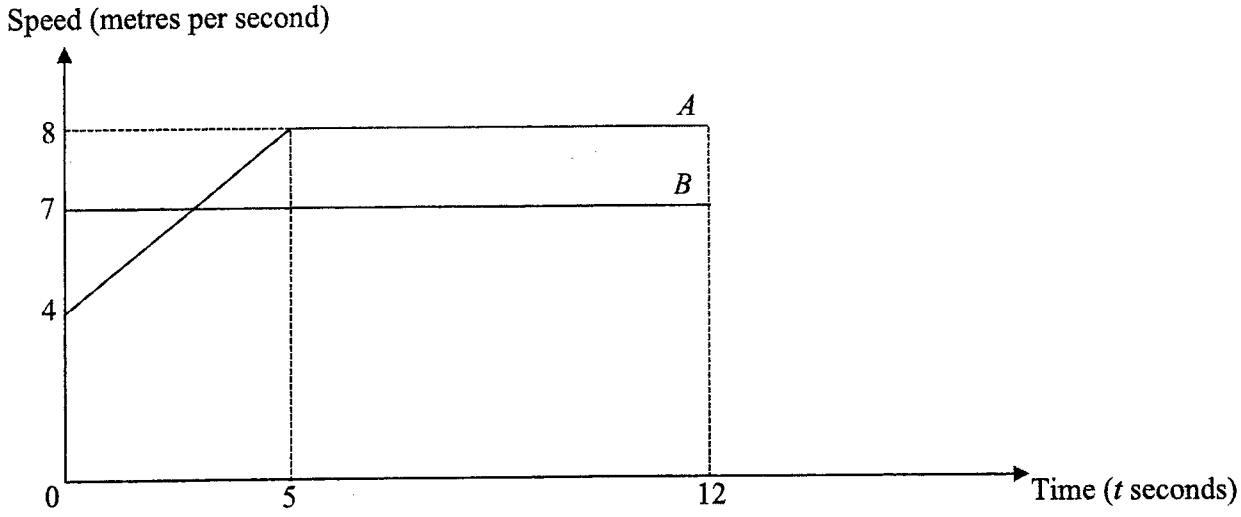

The diagram shows the speed-time graph of two objects, A and B, for the first 12 seconds of their journey. Both objects started at the same point and moved in the same direction.

(a) Find the speed of object A at $t = 2.5$.

Answer .....m/s [1]

(b) Determine whether object A has overtaken object B at $t = 5$.
Explain your answer.
Answer

[2]

More papers at www.testpapersfree.com

(c) Both objects slowed down at the same rate after 12 seconds.
Object *B* came to rest after a further 3.5 seconds.
Calculate the time taken for object *A* to come to rest.

Answer .....seconds [3]

More papers at www.testpapersfree.com

24

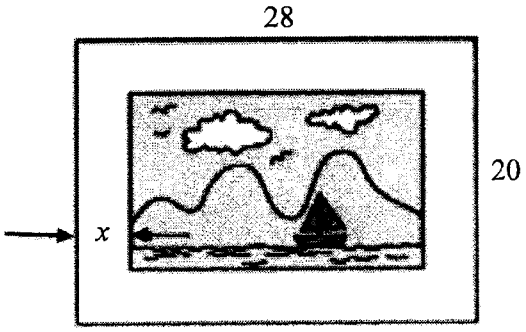

A picture frame measures 28 cm by 20 cm. A painted picture of area 300 cm^2 is placed on the frame with a border of uniform width of x cm on all four sides.

(a) Form an equation in x and show that $x^2 - 24x + 65 = 0$.
Answer

[3]

(b) Hence, find the width of the border. Give your answer to 2 decimal places.

Answer .....cm [3]

END OF PAPER

More papers at www.testpapersfree.com

BLANK PAGE

PartnerInLearning
435

More papers at www.testpapersfree.com

Name:	Register Number:	Class:

PRESBYTERIAN HIGH SCHOOL

MATHEMATICS
PAPER TWO

4048/02

15 August 2022 Monday 2 hours 30 minutes

PRESBYTERIAN HIGH SCHOOL PRESBYTERIAN HIGH SCHOOL PRESBYTERIAN HIGH SCHOOL PRESBYTERIAN HIGH SCHOOL
PRESBYTERIAN HIGH SCHOOL PRESBYTERIAN HIGH SCHOOL PRESBYTERIAN HIGH SCHOOL PRESBYTERIAN HIGH SCHOOL
PRESBYTERIAN HIGH SCHOOL PRESBYTERIAN HIGH SCHOOL PRESBYTERIAN HIGH SCHOOL PRESBYTERIAN HIGH SCHOOL
PRESBYTERIAN HIGH SCHOOL PRESBYTERIAN HIGH SCHOOL PRESBYTERIAN HIGH SCHOOL PRESBYTERIAN HIGH SCHOOL
PRESBYTERIAN HIGH SCHOOL PRESBYTERIAN HIGH SCHOOL PRESBYTERIAN HIGH SCHOOL PRESBYTERIAN HIGH SCHOOL

SECONDARY FOUR EXPRESS / FIVE NORMAL
PRELIMINARY EXAMINATION

DO NOT OPEN THIS QUESTION PAPER UNTIL YOU ARE TOLD TO DO SO.

INSTRUCTIONS TO CANDIDATES

Write your name, index number and class on all the spaces provided above.
Write in dark blue or black pen. You may use a soft pencil for any diagrams or graphs.
Do not use staples, paper clips, highlighters, glue or correction fluid.

Answer **all** questions.
If working is needed for any question, it must be shown with the answer.
Omission of essential working will result in loss of marks.
The use of an approved scientific calculator is expected, where appropriate.
If the degree of accuracy is not specified in the question, and if the answer is not exact, give the answer to three significant figures. Give answers in degrees to one decimal place.
For π, use either your calculator value or 3.142, unless the question requires the answer in terms of π.

The number of marks is given in brackets [ ] at the end of each question or part question.
The total number of marks for this paper is 100.
Note that all the diagrams in this paper are not drawn to scale.

For Examiner's Use											
Qn	1	2	3	4	5	6	7	8	9	10	*Marks Deducted*
Marks											

Category	Accuracy	Symbols	Others
Question			

Total Marks
100

This question paper consists of **25** printed pages (including this cover page) and **1** blank page.

PartnerInLearning
436
More papers at www.testpapersfree.com

Mathematical Formulae

Compound Interest

$$\text{Total amount} = P\left(1+\frac{r}{100}\right)^n$$

Mensuration

$$\text{Curved surface area of a cone} = \pi r l$$

$$\text{Surface area of a sphere} = 4\pi r^2$$

$$\text{Volume of a cone} = \frac{1}{3}\pi r^2 h$$

$$\text{Volume of a sphere} = \frac{4}{3}\pi r^3$$

$$\text{Area of triangle } ABC = \frac{1}{2}ab\sin C$$

$$\text{Arc length} = r\theta, \text{ where } \theta \text{ is in radians}$$

$$\text{Sector area} = \frac{1}{2}r^2\theta, \text{ where } \theta \text{ is in radians}$$

Trigonometry

$$\frac{a}{\sin A} = \frac{b}{\sin B} = \frac{c}{\sin C}$$

$$a^2 = b^2 + c^2 - 2bc\cos A$$

Statistics

$$\text{Mean} = \frac{\sum fx}{\sum f}$$

$$\text{Standard deviation} = \sqrt{\frac{\sum fx^2}{\sum f} - \left(\frac{\sum fx}{\sum f}\right)^2}$$

More papers at www.testpapersfree.com

1 **(a)** It is given that $V = \frac{2\pi}{3}(a-b)$.

(i) Evaluate V when $a = 2.8$ and $b = 1.7$.

Answer $V =$ ..... [1]

(ii) Express b in terms of V, π and a.

Answer ..... [2]

(b) Simplify $\frac{x}{10y} \div \frac{4xy^2}{5}$.

Answer ..... [2]

More papers at www.testpapersfree.com

(c) **(i)** Expand $(2p-q)^2$.

Answer ..... [1]

(ii) Given that $2p-q=7$ and $4p^2+q^2=63$, without solving for p and q, find the value of pq.

Answer $pq =$ ..... [2]

More papers at www.testpapersfree.com

2

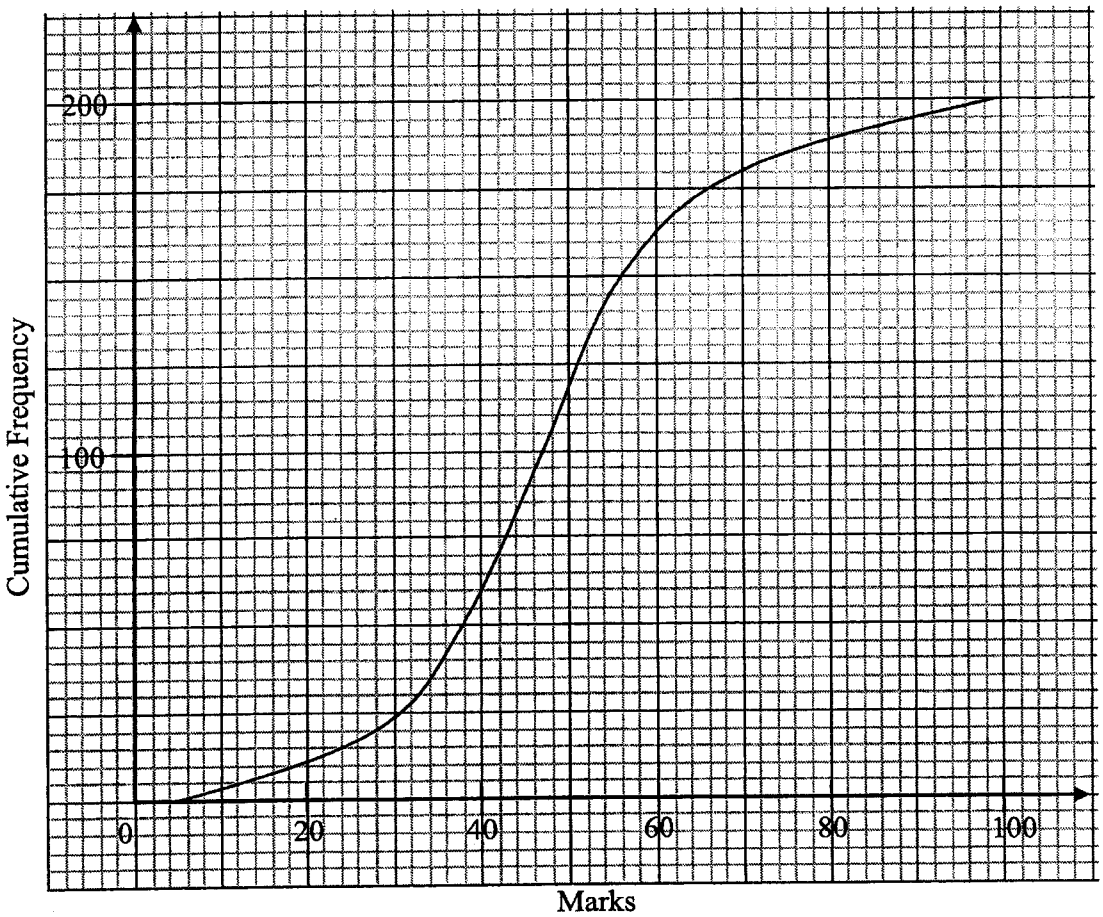

(a) The cumulative frequency curve illustrates the marks scored, out of 100, by 200 students for a Mathematics Test.

Use the curve to estimate

(i) the median marks scored,

Answer .....marks [1]

(ii) the interquartile range of the marks scored,

Answer .....marks [2]

(iii) the number of students who scored at least 66 marks.

Answer ..... [1]

More papers at www.testpapersfree.com

(b) 20 plants were selected at random and the number of flowers bloomed on each plant were recorded in the table below.

Number of flowers	1	2	3	4
Number of plants	1	10	6	3

(i) One of the plants is selected at random.
Find the probability that it has 3 flowers.

Answer ..... [1]

(ii) Two of the plants are selected at random, one after another.
Find, as a fraction in its simplest form, the probability that

(a) one of the plants had 1 flower, and the other plant had 2 flowers,

Answer ..... [2]

(b) both plants had the same number of flowers.

Answer ..... [2]

More papers at www.testpapersfree.com

3 **(a)** The energy consumption of households in Singapore for the year 2019, in kilo tonnes of oil equivalent (ktoe), is 747.2.

Source: https://www.statista.com/statistics/973038/singapore-household-related-energy-consumption/

The International Energy Agency defines one tonne of oil equivalent (toe) to be:

1 tonne of oil equivalent (toe) = 11 630 kilowatt hours (kWh)

(i) Calculate the total amount of energy consumed by households in kWh.
Give your answer in standard form correct to 3 significant figures.

Answer .....kWh [2]

(ii) From 2015 to 2019, the energy consumption of households has increased by 6%.
Calculate the energy consumption of households in 2015.
Give your answer to the nearest ktoe.

Answer .....ktoe [2]

More papers at www.testpapersfree.com

(b) Andrea and Bella are two sale promoters who work at a Beauty Pop-up Store.
The table below shows the number of beauty products each of them sold in the month of July.

	Eye Cream	Face Serum	Lip Balm
Andrea	21	28	10
Bella	27	20	8

(i) Represent the above information in a 2×3 matrix, **M**.

Answer $\mathbf{M} = \begin{pmatrix} & & \\ & & \end{pmatrix}$ [1]

(ii) The commission for each eye cream, face serum and lip balm sold is \$1.20, \$1.50 and \$1.00 respectively. Represent the commission in a 3×1 column matrix **F**.

Answer $\mathbf{F} =$ [1]

(iii) Evaluate the matrix $\mathbf{N}=\mathbf{MF}$.

Answer $\mathbf{N} =$ [2]

(iv) State what each element of **N** represent.

Answer

.....

.....[1]

(v) If the commission for each eye cream sold remains the same, while the commission for each face serum sold is reduced by 6% and the commission for each lip balm is increased by 10%, write down a matrix **Q** such that **QF** represents the new amount of commission for each of the three beauty products.

Answer $\mathbf{Q} =$ [1]

More papers at www.testpapersfree.com

4

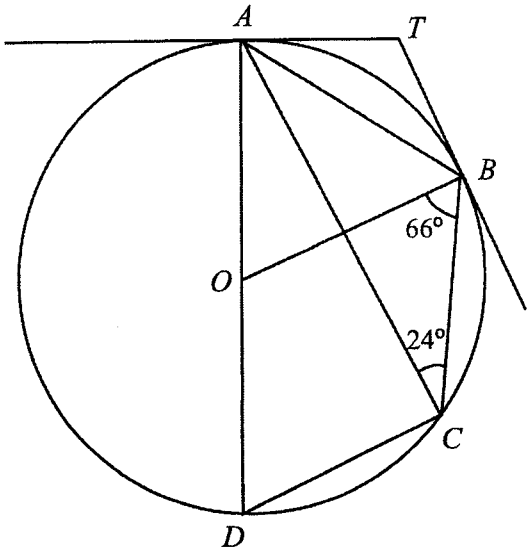

In the diagram below, O is the centre of the circle passing through A, B, C and D.
AD is the diameter of the circle, and AT and BT are tangents to the circle.
Angle $ACB = 24^\circ$ and angle $OBC = 66^\circ$.

(a) Find angle AOB.
Give a reason for each step of your working.

Answer Angle AOB = ...° [2]

(b) Find angle DAB.
Give a reason for each step of your working.

Answer Angle DAB = ...° [2]

More papers at www.testpapersfree.com

(c) Find angle ATB.
Give a reason for each step of your working.

Answer Angle ATB = ... ° [2]

(d) Find angle ADC.
Give a reason for each step of your working.

Answer Angle ADC = ... ° [2]

(e) Show that $OBCD$ is a trapezium.
Answer

[2]

More papers at www.testpapersfree.com

5 **(a)** **(i)** The first four terms of a sequence are 1, 4, 7 and 10.
Express the nth term of this sequence in terms of n.

Answer ..... [1]

Consider another sequence of numbers given below.

$$v_1 = 2^2 - 1$$
$$v_2 = 2^3 - 4$$
$$v_3 = 2^4 - 7$$
$$v_4 = 2^5 - 10$$
$$\vdots$$

(ii) Write down an expression for v_5.

Answer ..... [1]

(iii) Write down, without simplifying, an expression in terms of n, for v_n of this sequence.

Answer ..... [1]

(iv) Show that $v_{11} = 4065$.
Answer

[1]

(v) Hence or otherwise, determine the smallest value of n such that $v_n > 65000$.

Answer $n =$ ..... [1]

More papers at www.testpapersfree.com

(b) **(i)** Four of the interior angles of a hexagon are each 105°.
One of the remaining interior angles is three times larger than the other interior angle.
Find the size of the smaller interior angle.

Answer .....$^\circ$ [3]

(ii) Given that an n-sided regular polygon has an exterior angle of 24°, find the number of sides of this polygon.

Answer .....sides [2]

More papers at www.testpapersfree.com

6

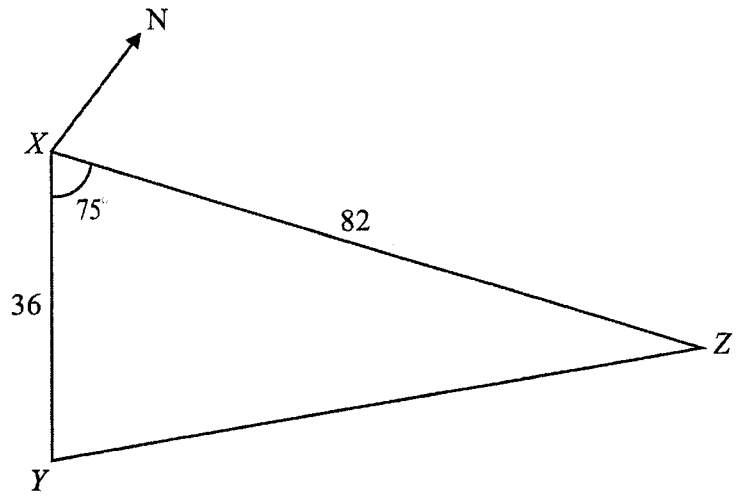

X, Y and Z are points on horizontal ground such that Z is due east of X.
It is also given that $XY = 36$ m, $XZ = 82$ m and angle $YXZ = 75°$.

Calculate

(a) YZ,

Answer .....m [3]

(b) the bearing of Y from Z,

Answer .....° [3]

More papers at www.testpapersfree.com

(c) the shortest distance from X to YZ.

Answer .....m [2]

T is the top of a vertical pole erected at X.

The greatest angle of elevation of T when viewed along YZ is 10°.

(d) Find the height of the pole TX.

Answer .....m [2]

More papers at www.testpapersfree.com

7

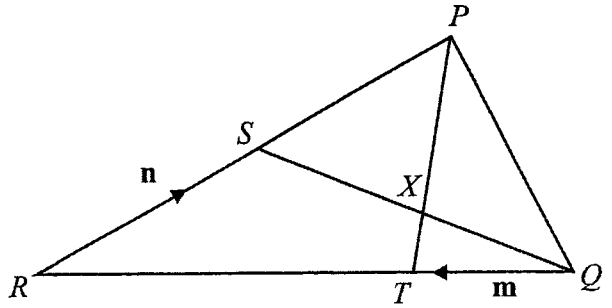

In the diagram below, $QR = 3QT$ and $XP = 3TX$. S is the midpoint of PR. $\overrightarrow{QT} = \mathbf{m}$ and $\overrightarrow{RS} = \mathbf{n}$.

(a) Express in terms of **m** and **n**, as simply as possible,

(i) $\overrightarrow{QS}$,

Answer ..... [2]

(ii) $\overrightarrow{TP}$.

Answer ..... [2]

(b) Show that $\overrightarrow{QX} = \frac{3}{2}\mathbf{m} + \frac{1}{2}\mathbf{n}$.

Answer

[3]

More papers at www.testpapersfree.com

(c) Calculate the value of

(i) $\frac{QX}{QS}$,

Answer ..... [1]

(ii) $\frac{\text{area of triangle } PQX}{\text{area of triangle } PQT}$,

Answer ..... [1]

(iii) $\frac{\text{area of triangle } PSX}{\text{are of triangle } QXT}$.

Answer ..... [1]

More papers at www.testpapersfree.com

8

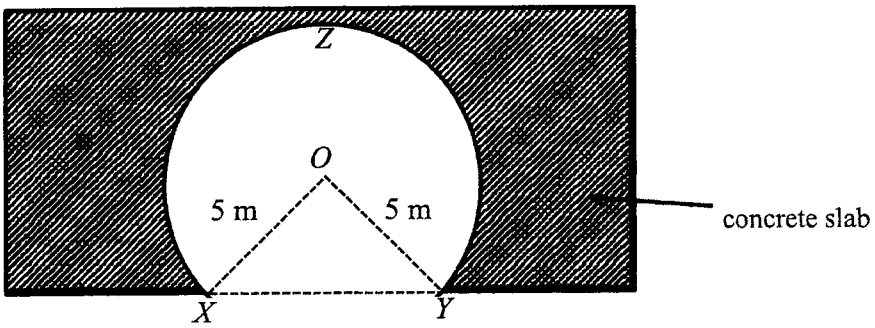

The diagram below shows the major segment XZY, of circle centre O, which is the cross-section of a 250 m long tunnel and track.

It is given that $OX = OY = 5$ m and the perimeter of $OXZYO$ is 32 m.

(a) Show that the reflex angle XOY is 4.4 radians.

Answer

[2]

(b) Find the total internal surface area of the tunnel and its track.

Answer .....m^2 [4]

More papers at www.testpapersfree.com

(c)

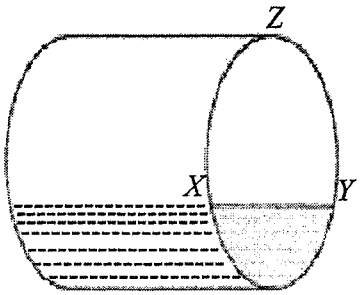

The major segment of circle *XYZ*, can also be represented as the uniform cross-section of a circular container, **not filled** with sand sediment, as shown below.

The container is 8 m long.
Calculate the volume of the container which is **not filled** with sand sediment.

Answer .....m^3 [4]

More papers at www.testpapersfree.com

9 Arnold bought a newborn Labrador Retriever. He recorded the mass of the puppy every Sunday morning. The table below shows some of the values captured, except when $t = 2$.

Age of puppy (t weeks)	0	1	2	3	4	5	6	7
Mass (m kg)	0.3	0.5		1.4	2.0	3.9	6.4	10.7

(a)

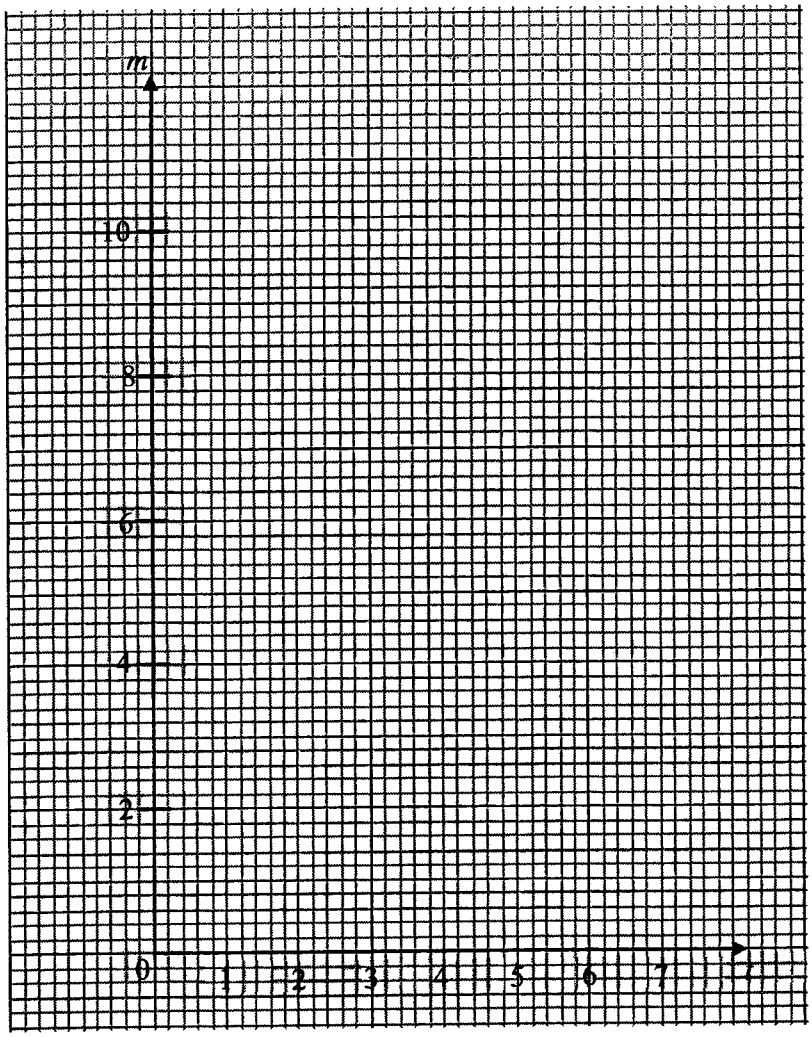

On the grid, plot the points given in the table for $0 \le t \le 7$ and join them with a smooth curve.

[3]

(b) Arnold had forgotten to measure the puppy's mass in the second week. Use your graph to estimate the mass of the puppy in the second week.

Answer .....kg [1]

(c) Use your graph to estimate the age of the puppy when its mass is 4.5 kg.

Answer .....weeks [1]

More papers at www.testpapersfree.com

(d) **(i)** By drawing a suitable tangent, find the gradient of the curve at $t = 5$.

Answer ..... [2]

(ii) What does this gradient represent?

Answer

[1]

(e) The mass of the Labrador Retriever may be estimated by the function $m = ab^{t}$, where a and b are constants. Suggest appropriate values of a and of b.

Answer $a =$ ..... , $b =$ ..... [2]

More papers at www.testpapersfree.com

10

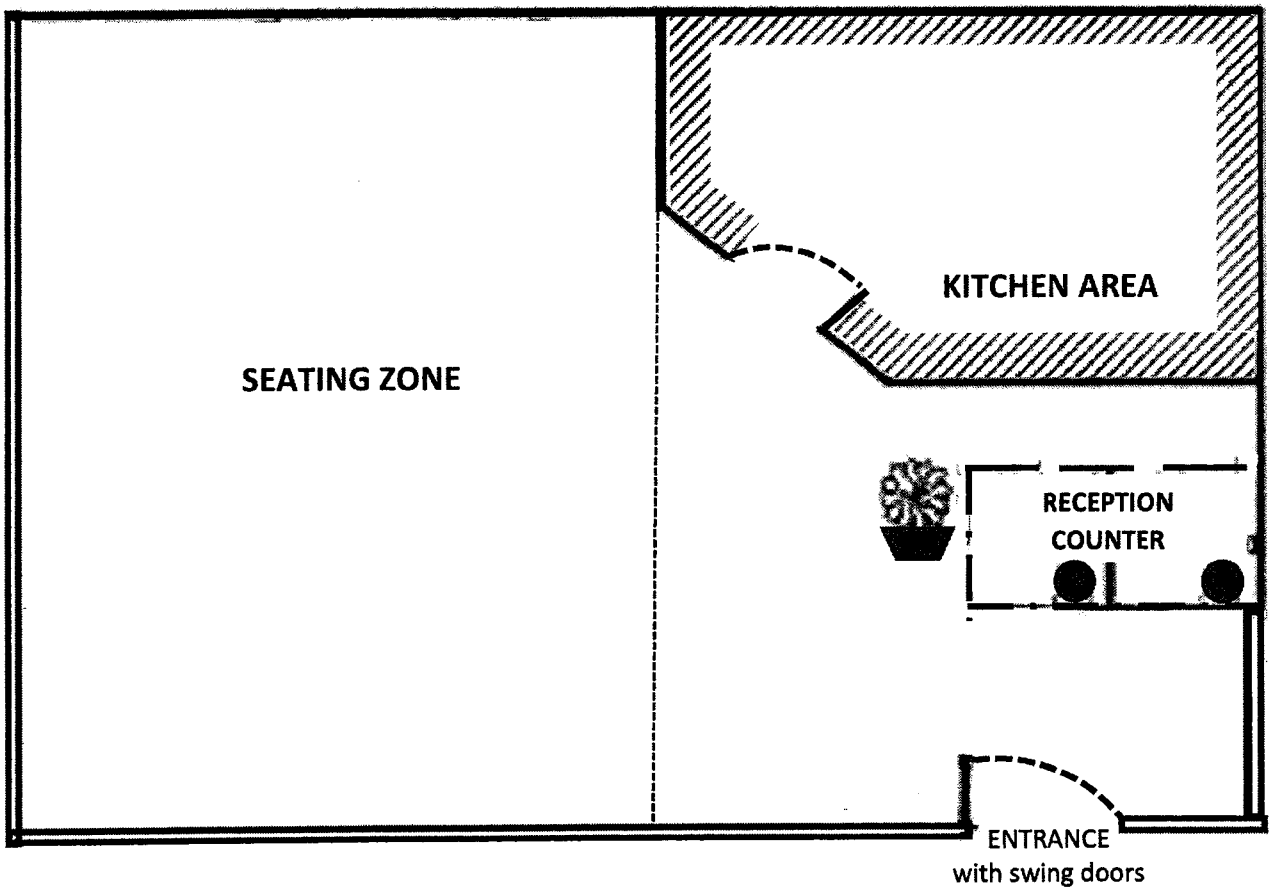

Christy owns a café and the floor plan is shown below.

Legend

Scale 1 cm : 2 m

Wall (you may assume negligible thickness in the calculations)

Floor to ceiling glass panels (you may assume negligible thickness in the calculations)

The floor of the demarcated **seating zone** is covered in tiles.

Christy decides to renovate her café by changing all the floor tiles and repaint the walls in the seating zone and the ceiling of the whole café.

Information on floor tiles, paint and other charges for renovation is shown in the table on the next page.

More papers at www.testpapersfree.com

Information on Floor Tiles (inclusive of 7% Goods and Services Tax)			
Cost of Floor Tiles (sold in stacks of 8)		Choice	
	Tiles dimensions (in mm)	500×500	300×600
	Cost per stack ($)	48	40
Cost of Thinset Mortar 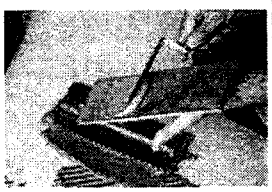	Cost of 1 bag ($)	32.50	
	Number of bags required 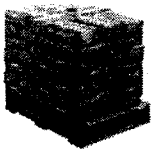	40	

Information on Paint		
Type of Paint	Odour-less Anti Mould Ceiling White (For ceiling only)	Odour-less EasyWash (For walls only)
Capacity per tin (in litres)	5	5
Area coverage (in m^2) per litre	10	13
Number of coats of paint needed	2	2
Cost per tin ($) (inclusive of 7% Goods and Services Tax)	33.20	43.50

Source: https://www.nipponpaint.com.sg/store/product-category/interior-paints/

Charges of Contractor for Renovation (inclusive of 7% Goods and Services Tax)				
Labour cost	Removal of existing floor tiles & paint	Installation of floor tiles	Painting of walls and ceiling	Disposal of rubbish
Cost ($) (inclusive of 7% Goods and Service Tax)	1800	500	1600	120

More papers at www.testpapersfree.com

On top of the renovation, Christy also intends to purchase new sets of tables and chairs to replace the old ones in the seating zone. **Each set (which contains one table and four chairs)** costs $995 (inclusive of 7% Goods and Services Tax).

(a) The seating zone can fit **18 sets** in the seating zone.
Calculate the total cost (inclusive of 7% Goods and Services Tax) of these 18 sets of tables and chairs which Christy intends to buy.

Answer $ ..... [1]

(b) Find the floor area of the seating zone which is to be covered with new floor tiles.
Give your answer in square metres.

Answer ..... m^2 [2]

More papers at www.testpapersfree.com

The ceiling height in the café is 3.5 metres high.

(c) Calculate the total area, in square metres, of the walls in the seating zone and ceiling of the whole café, which will be repainted.

Answer .....m^2 [3]

(d) Christy decides to set aside a sum of **$30 000** for the renovation and to purchase new sets of tables and chairs in the café.

Explain if the sum of money is sufficient. Justify your answers and show your calculations clearly.

Answer

More papers at www.testpapersfree.com

Continuation of writing space for Question 10.

[7]

END OF PAPER

More papers at www.testpapersfree.com

BLANK PAGE

More papers at www.testpapersfree.com

More papers at www.testpapersfree.com